Funny and/or Clever Test Answers!

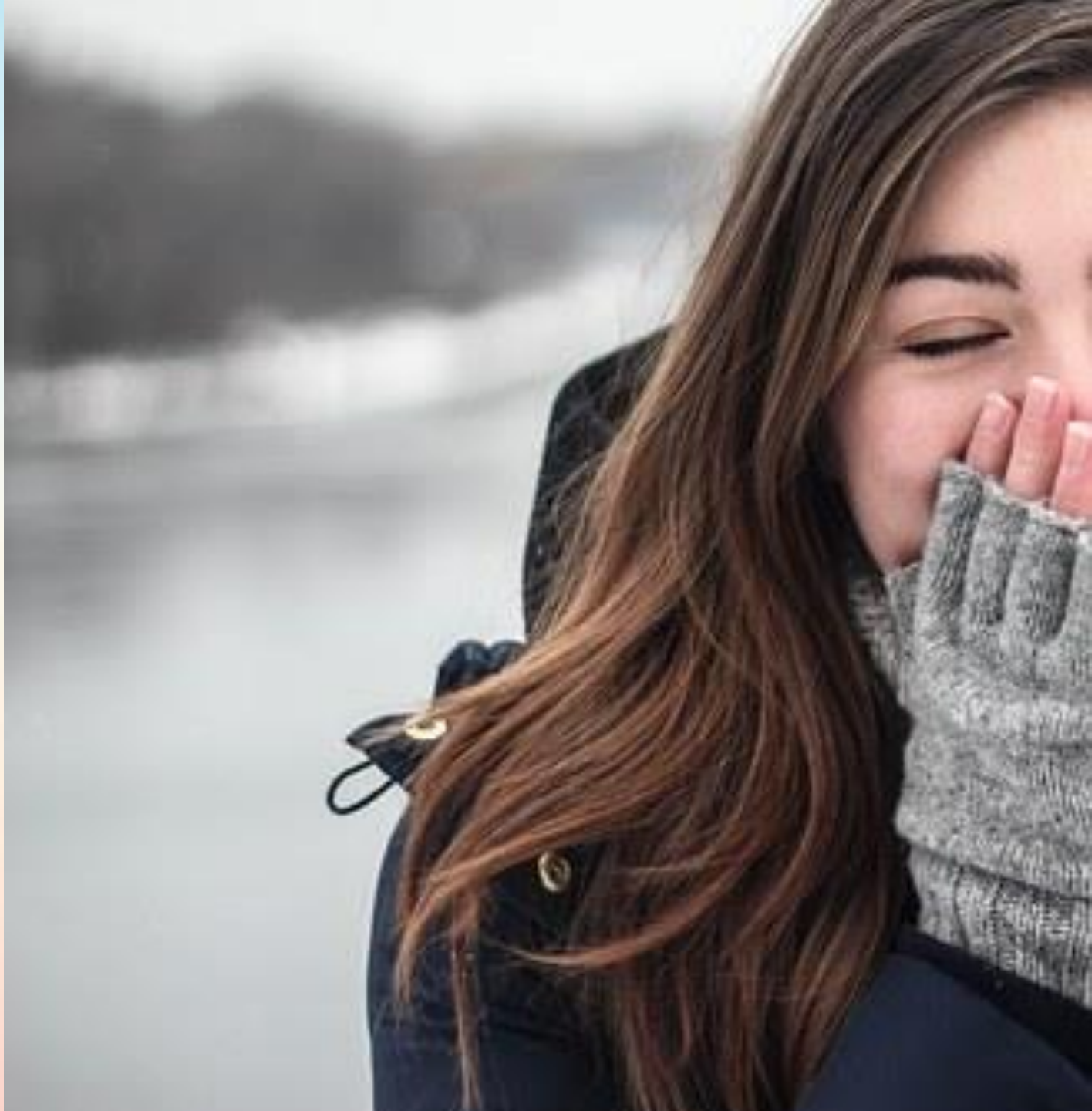

Q:Write information about Ancient Egypt.

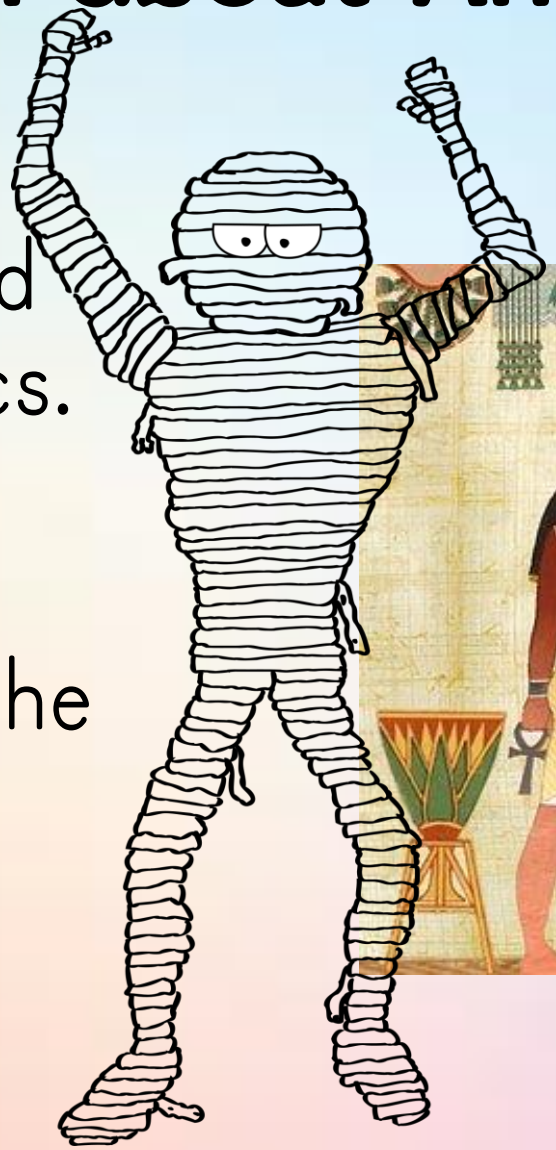

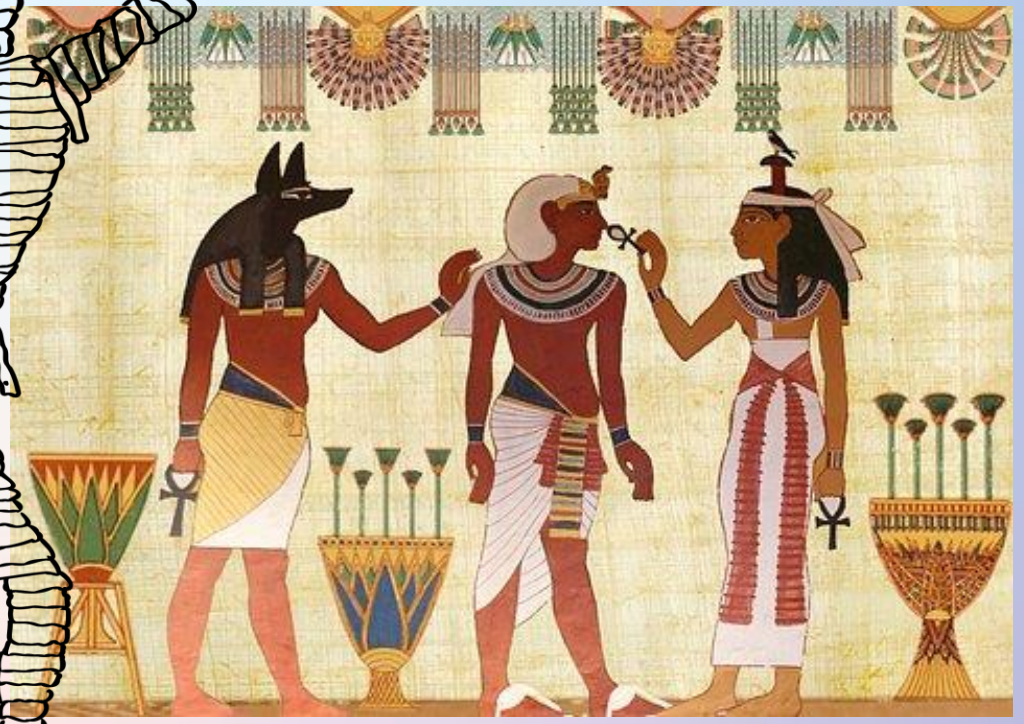

A: Ancient Egypt was inhabited by mummies and they all wrote in hydraulics. They lived in the Sarah Dessert and travelled by Camelot. The climate of the Sarah is such that the inhabitants have to live elsewhere.

Q. What is the highest frequency that a human can register?

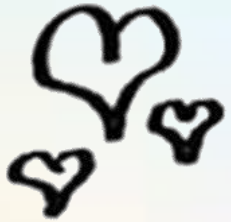

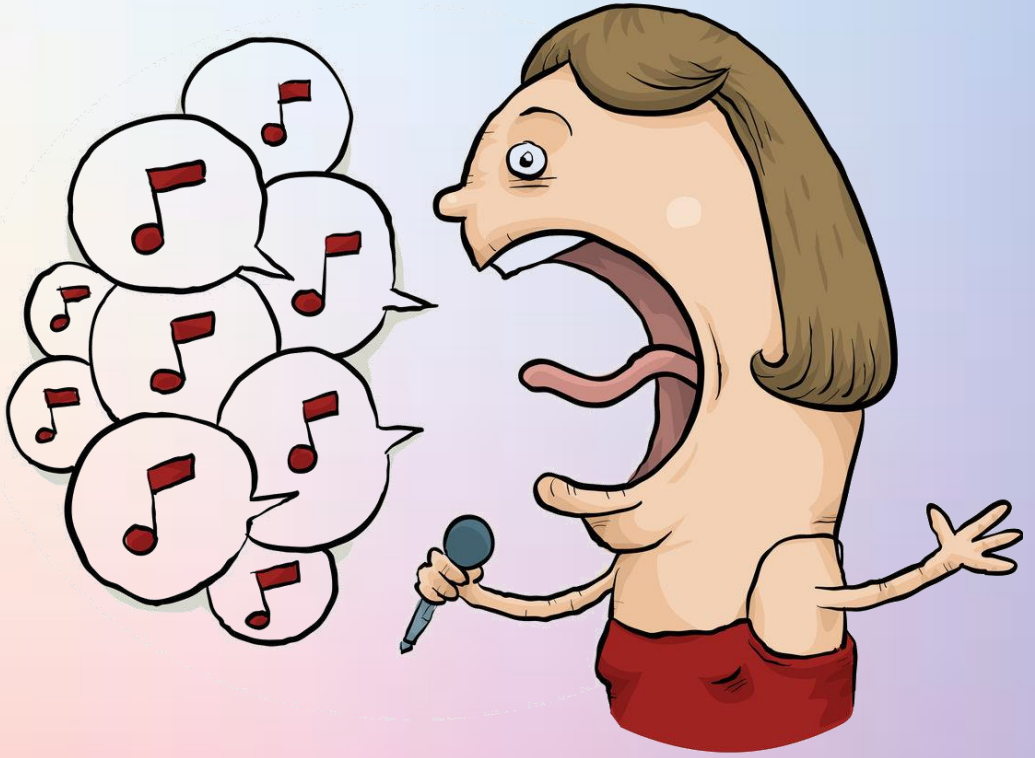

Answer:

Mariah Carey.

Q: Draw a picture of what you will look like in 100 years.

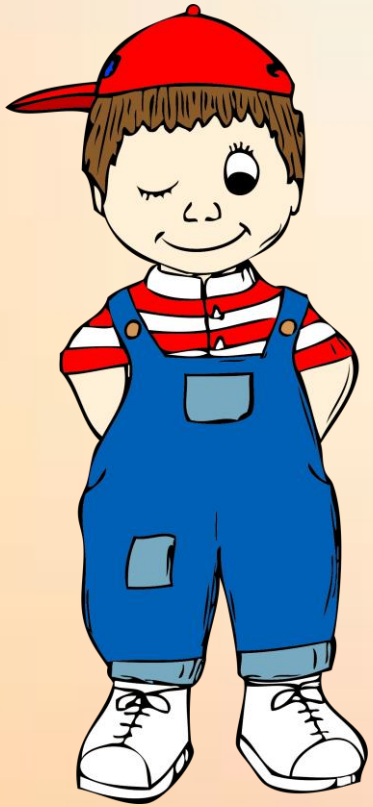

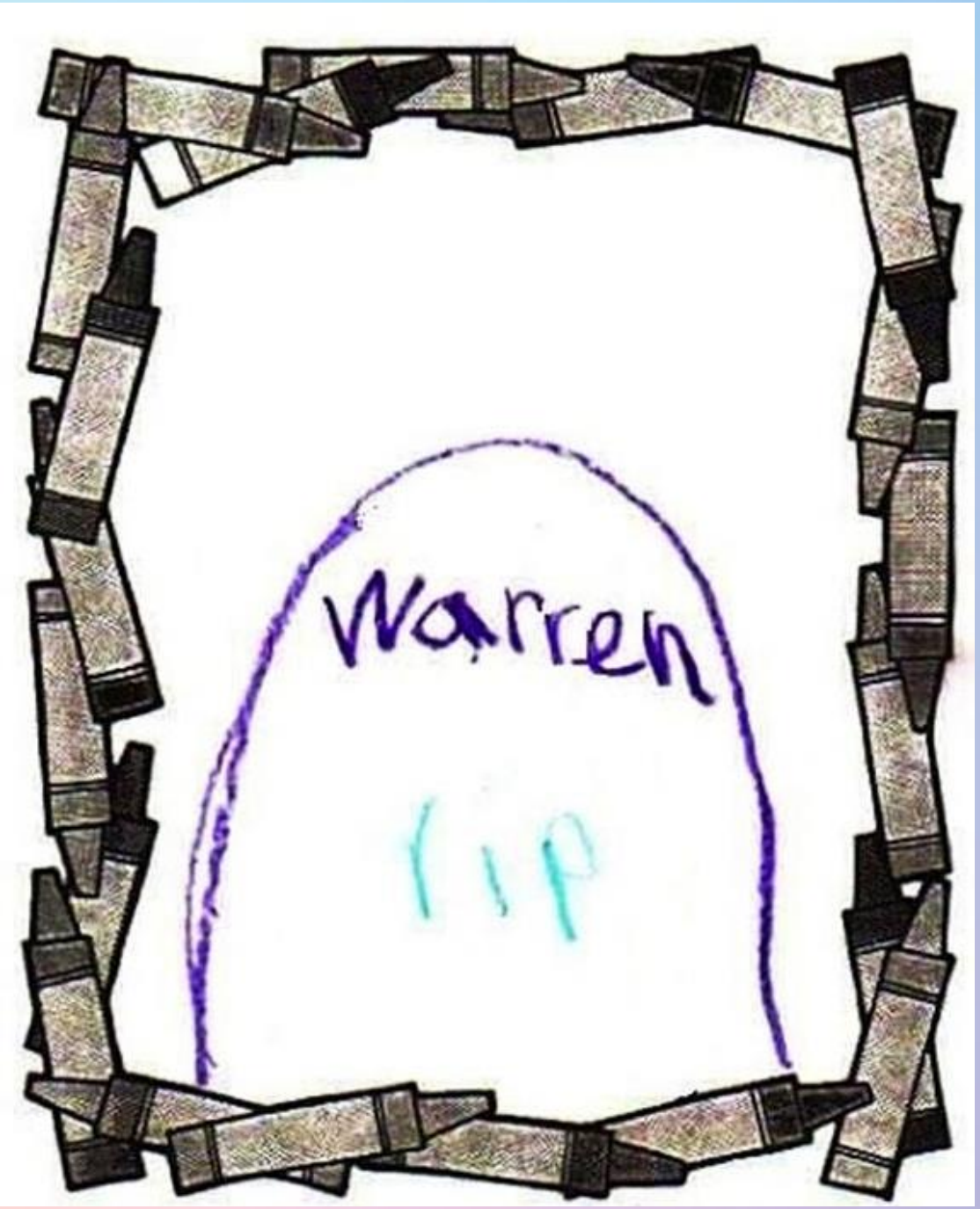

Answer:

Q: Who were the Ancient Greeks?

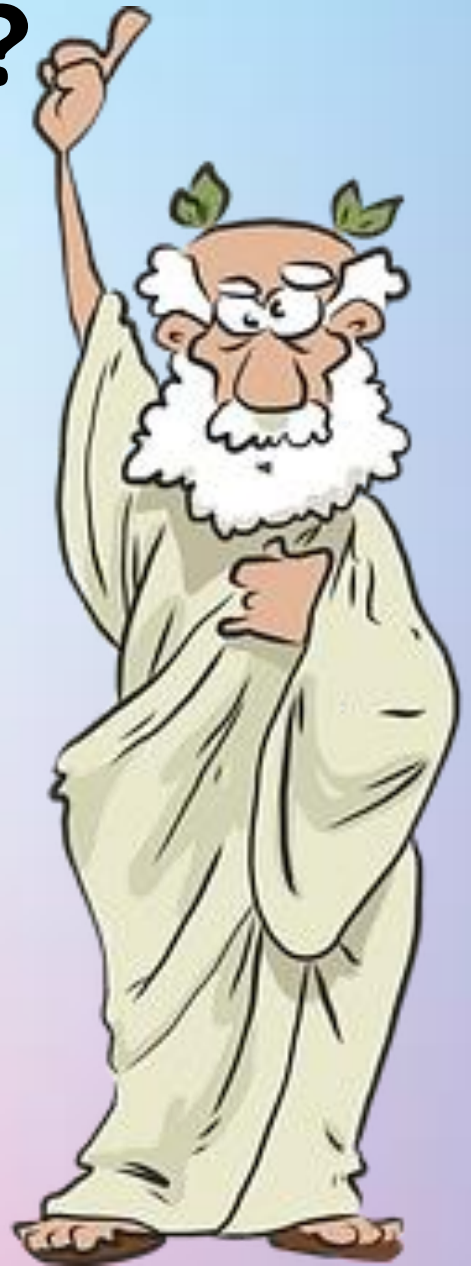

A: The Greeks were a highly sculptured people, and without them we wouldn't have history. The Greeks also had myths. A myth is a female moth.

Q: What is the effect?

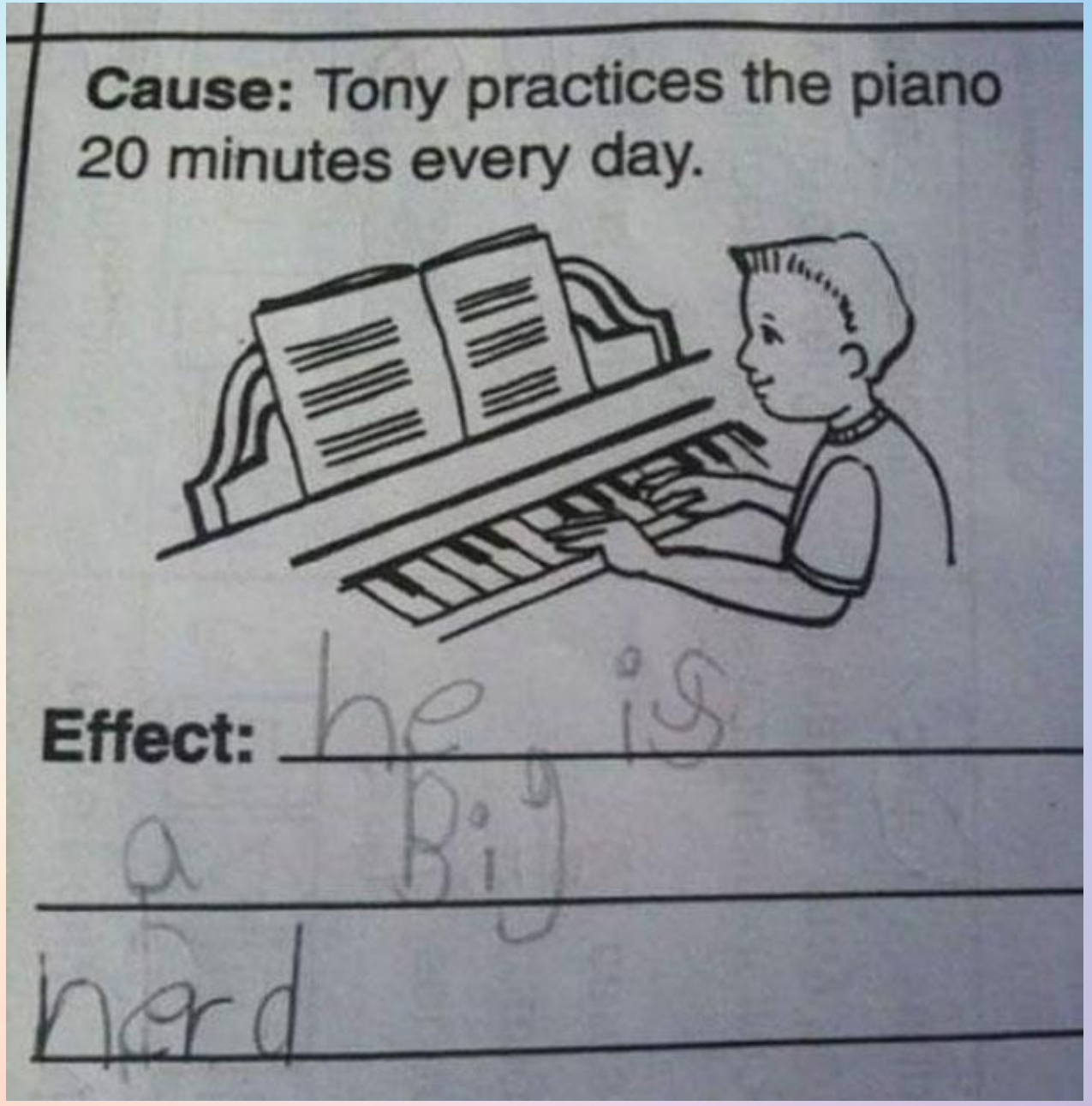

Answer:

Q: What happens when you breathe?

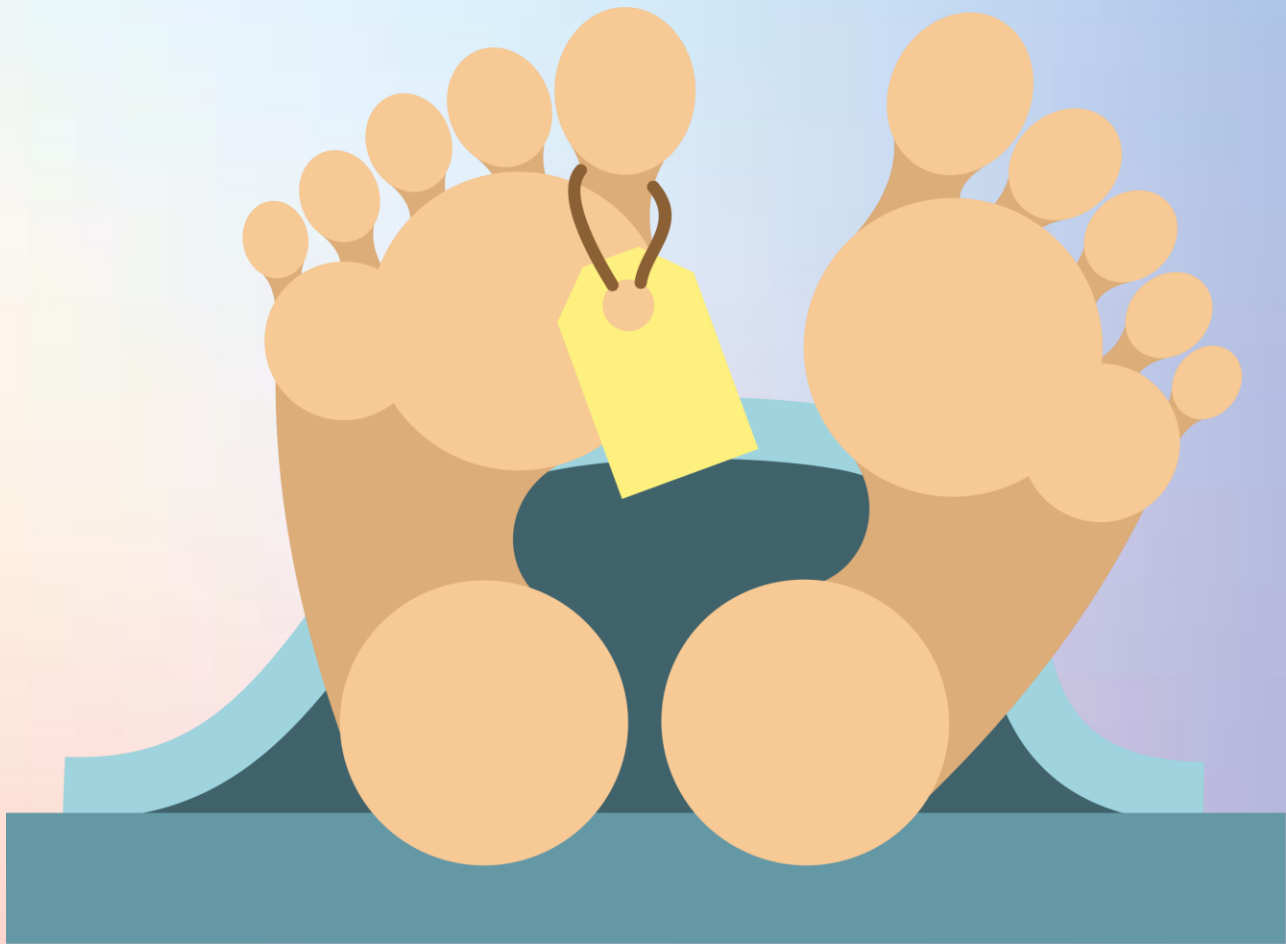

A: When you breath, you inspire. When you don't breath, you expire.

Question and Answer

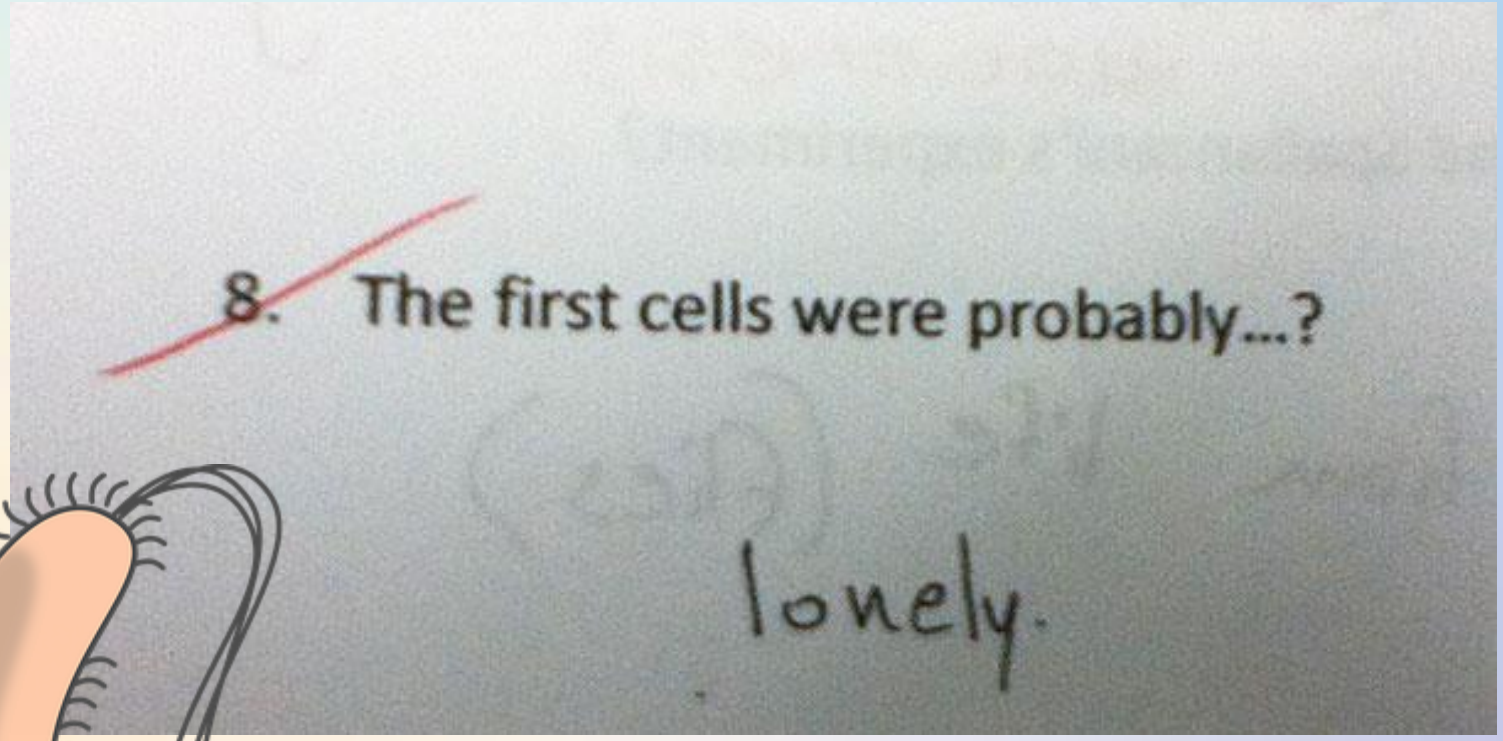

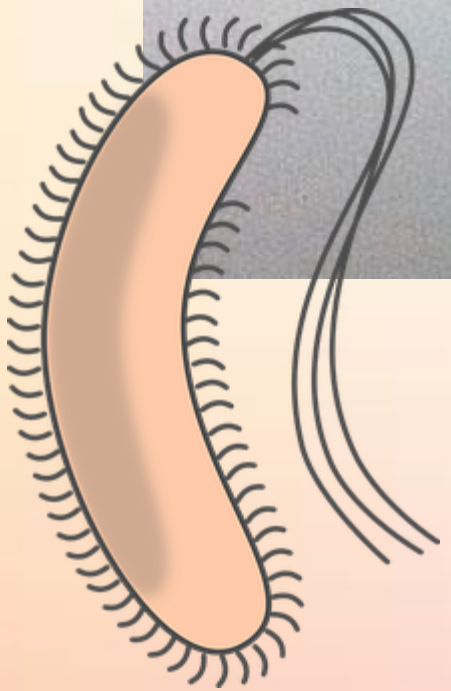

Question and Answer

What ended in 1896?

1895

Q: Who was Socrates?

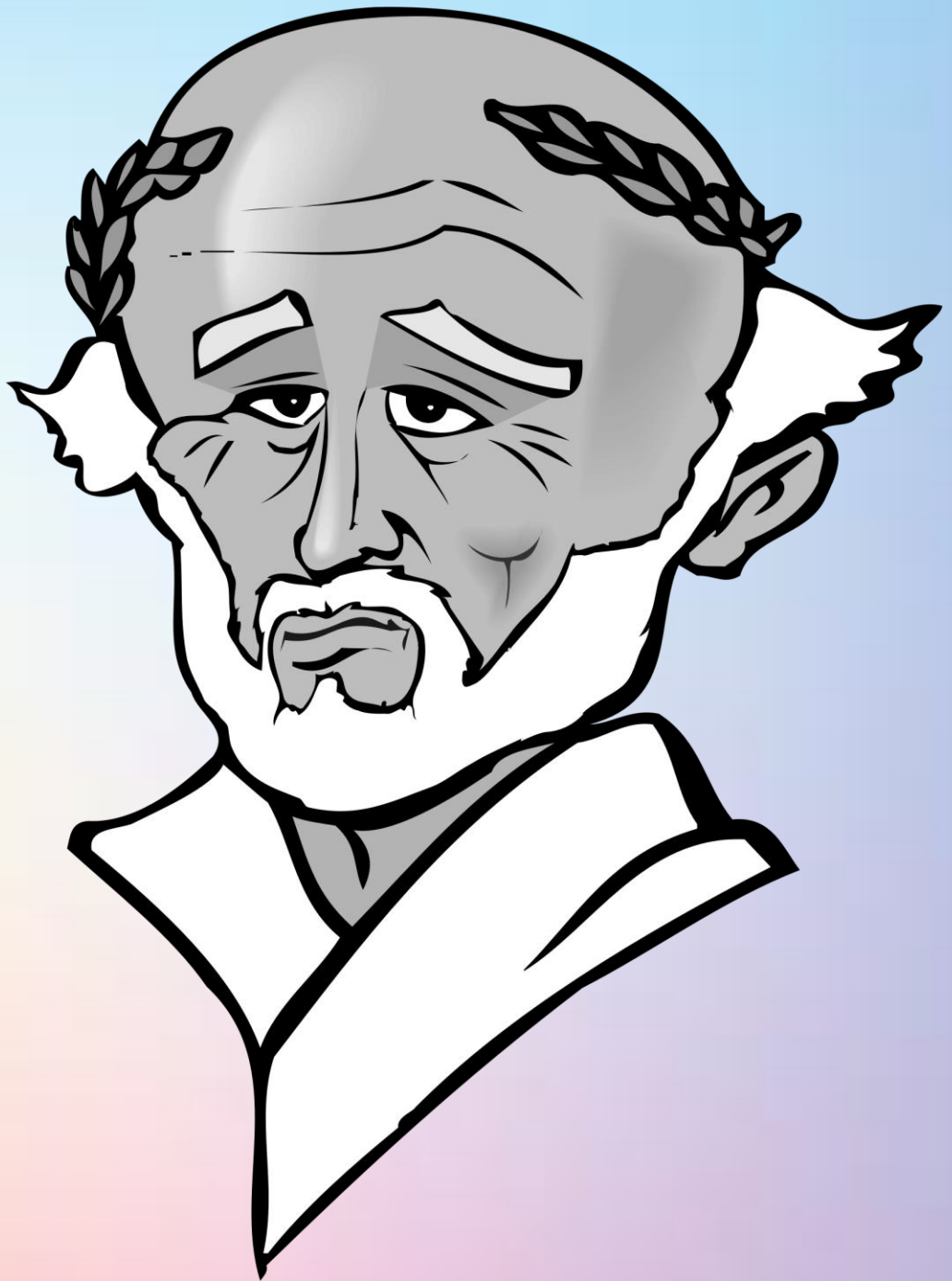

A: Socrates was a famous Greek teacher who went around giving people advice. They killed him. Socrates died from an overdose of wedlock. After his death, his career suffered a dramatic decline.

Q: What is the equator?

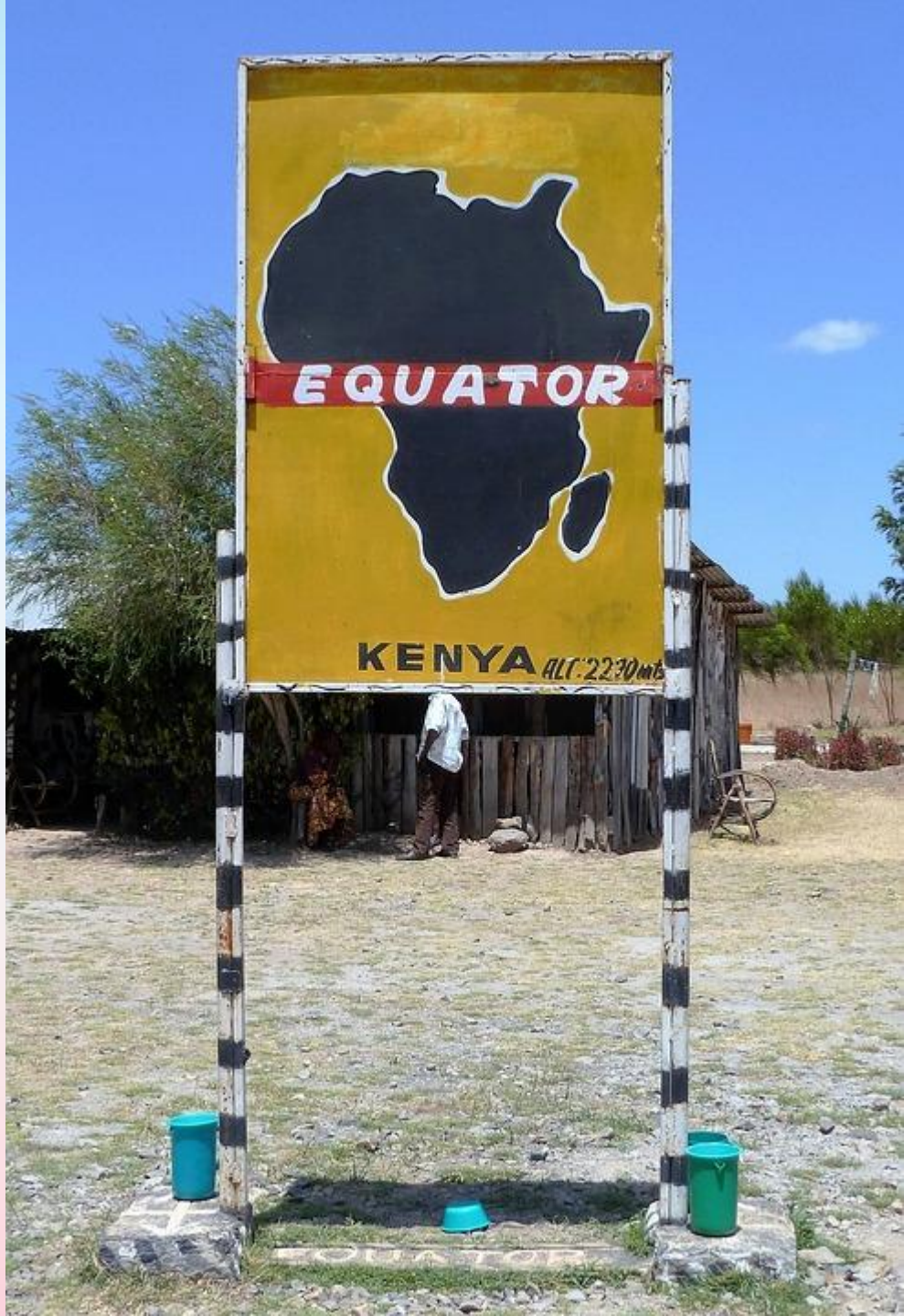

A: The equator is a managerie lion running around Earth through Africa.

Q: Name the quadrilaterals.

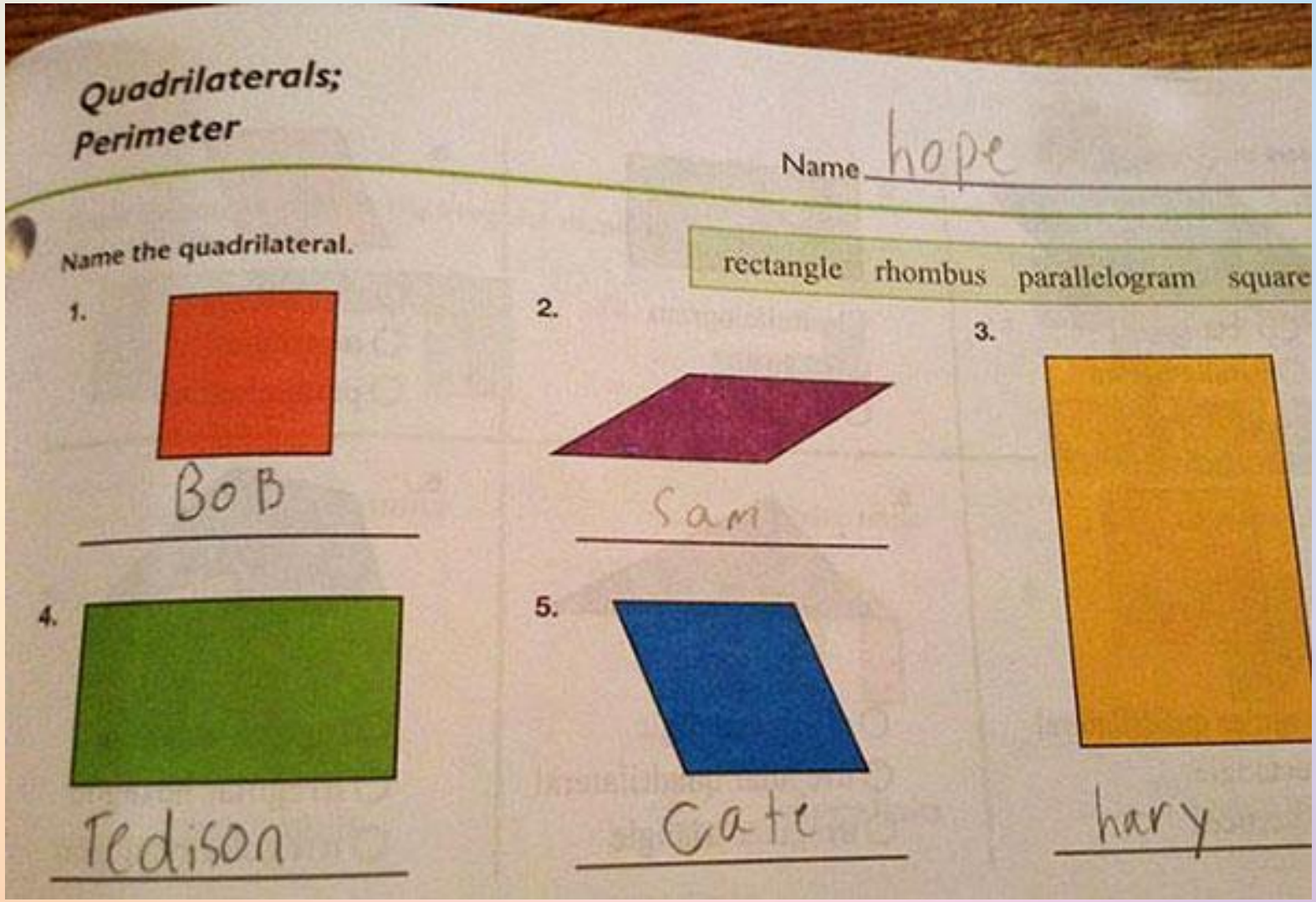

Answer:

Q: What happened in the first Olympic Games?

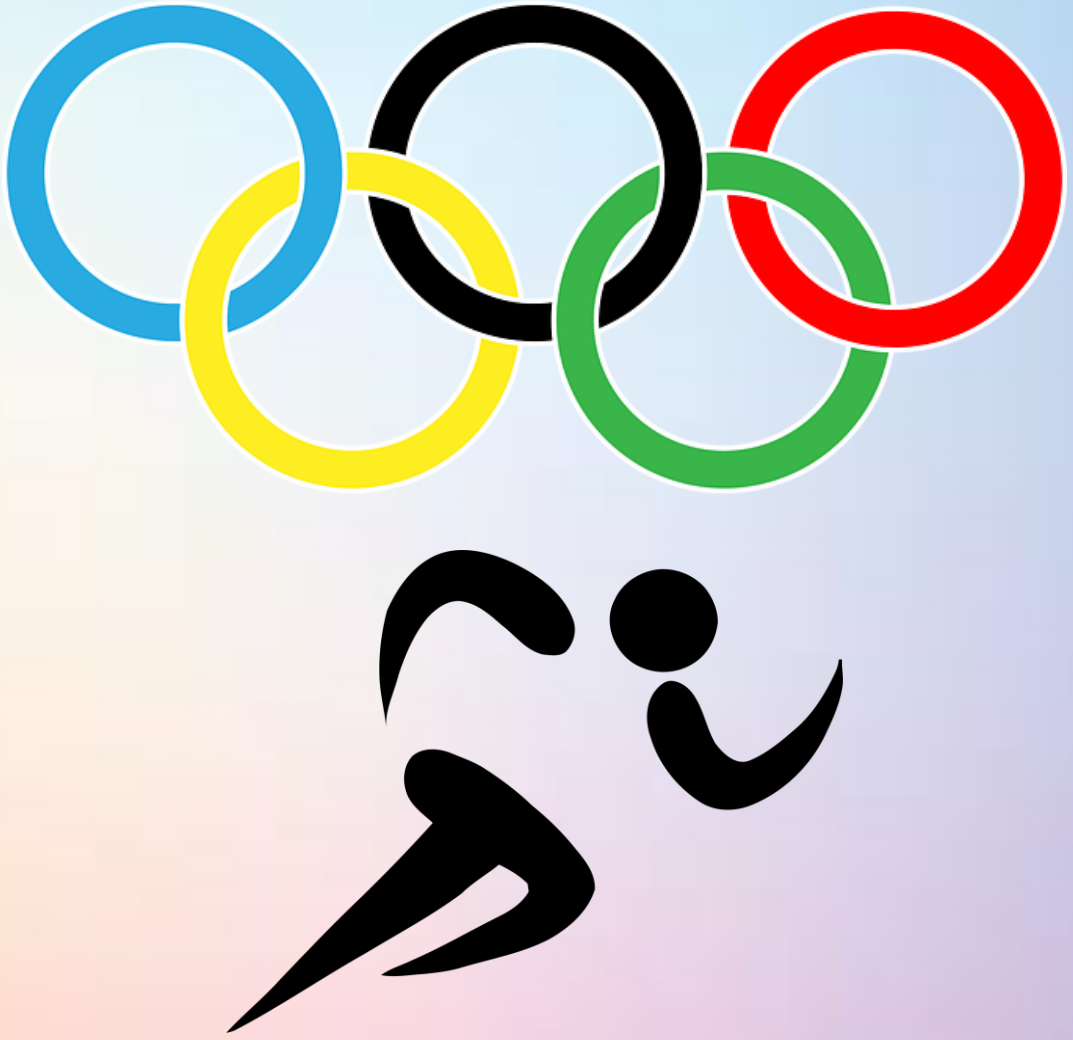

A: In the Olympic games, Greeks ran races, jumped, hurled the biscuits, and threw the java.

Question and Answer

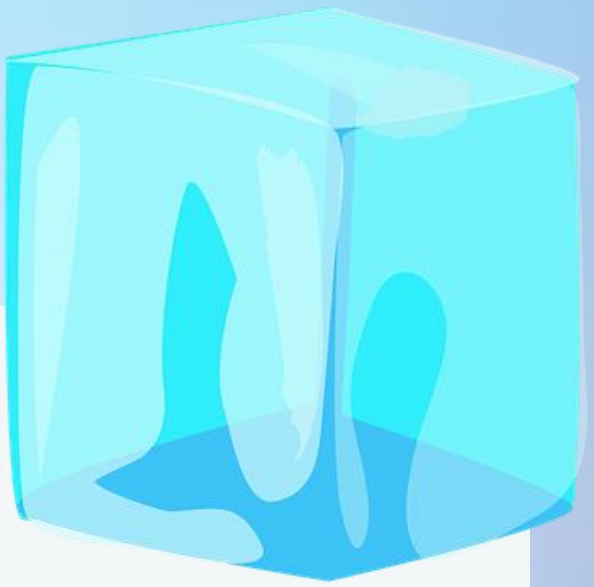

Transparency Worksheet 23

Hard and Soft Water

1. Briefly explain what hard water is. ice

2. Note that calcium is one of the solids dissolved in ocean water. Describe two ways by which calcium end up in sediments and

Q: What do these stand for?

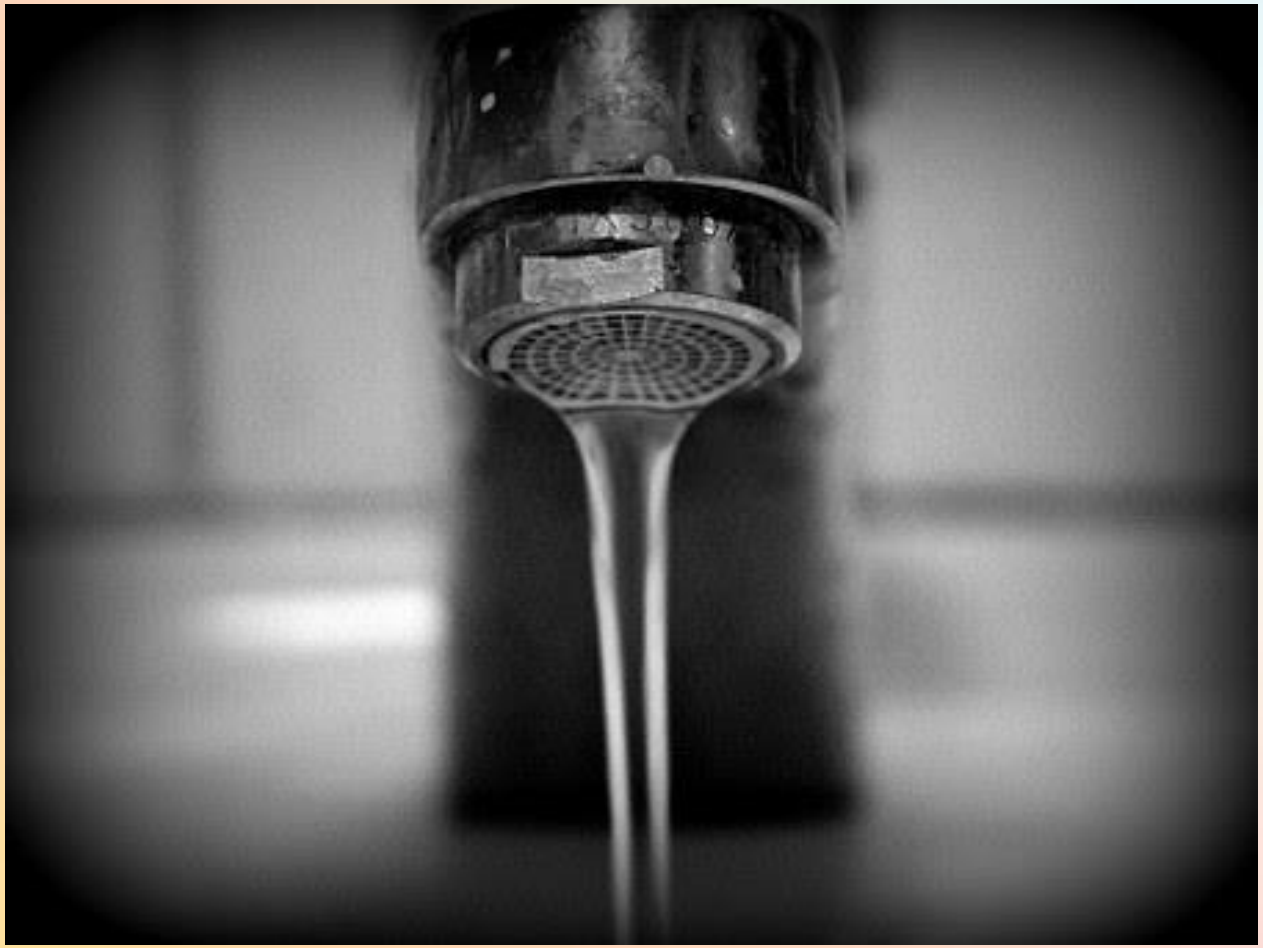

H_2O

CO_2

A:

H2O is hot water.

CO2 is cold water.

Question and answer

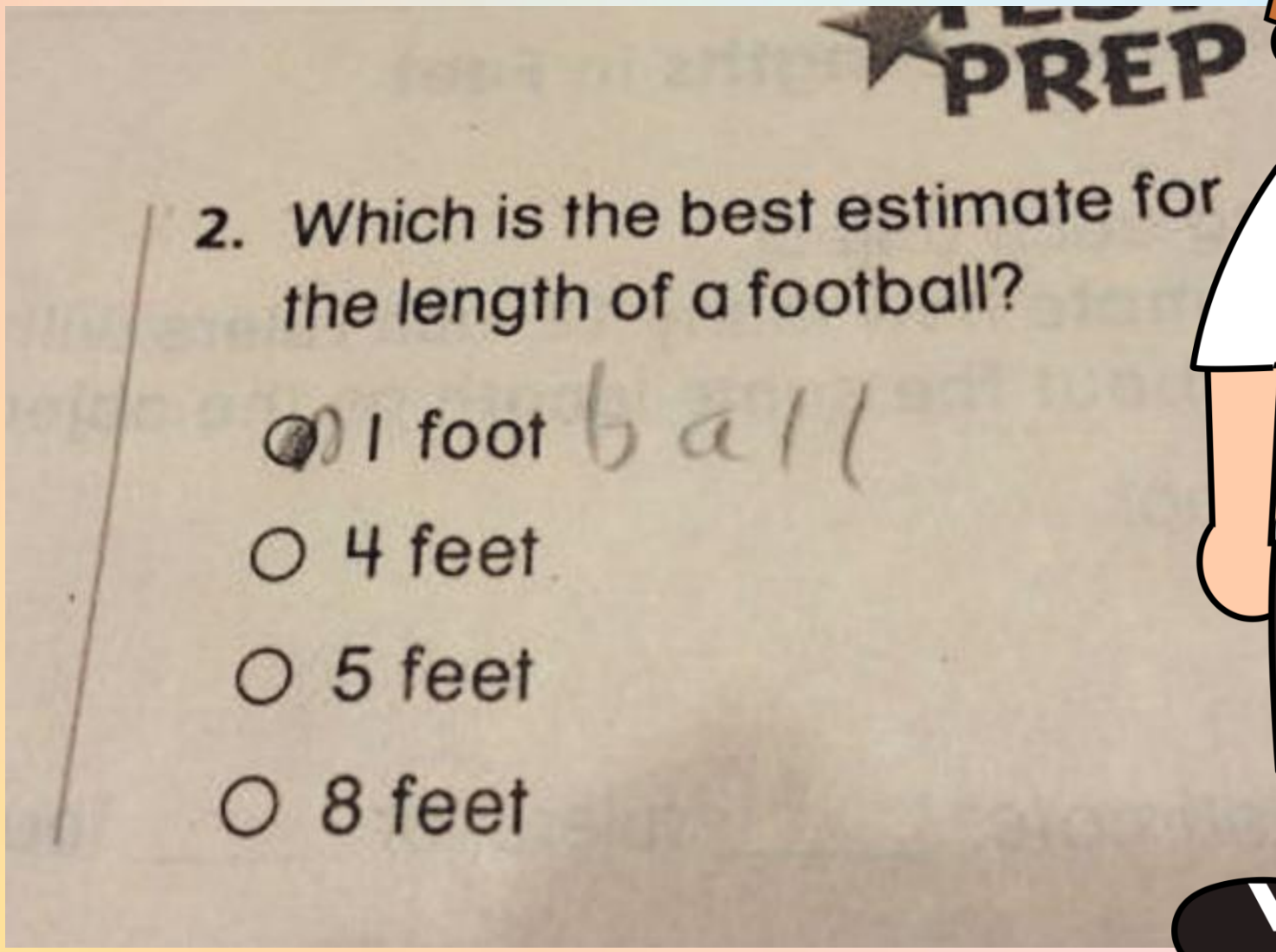

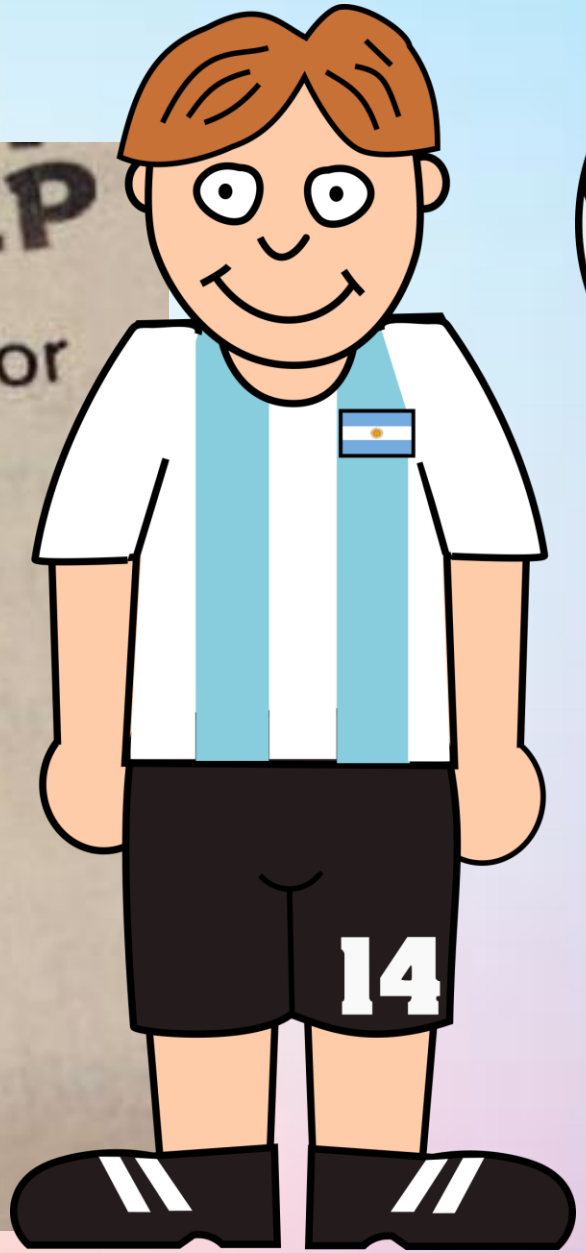

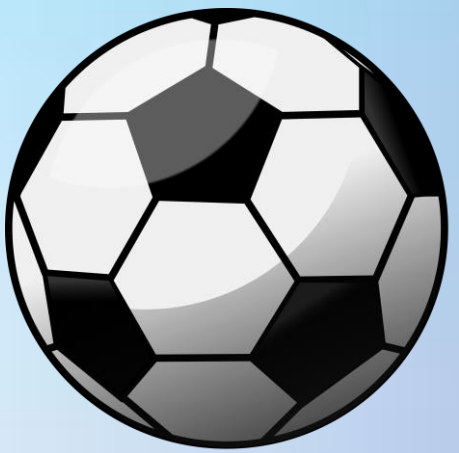

Question and Answer

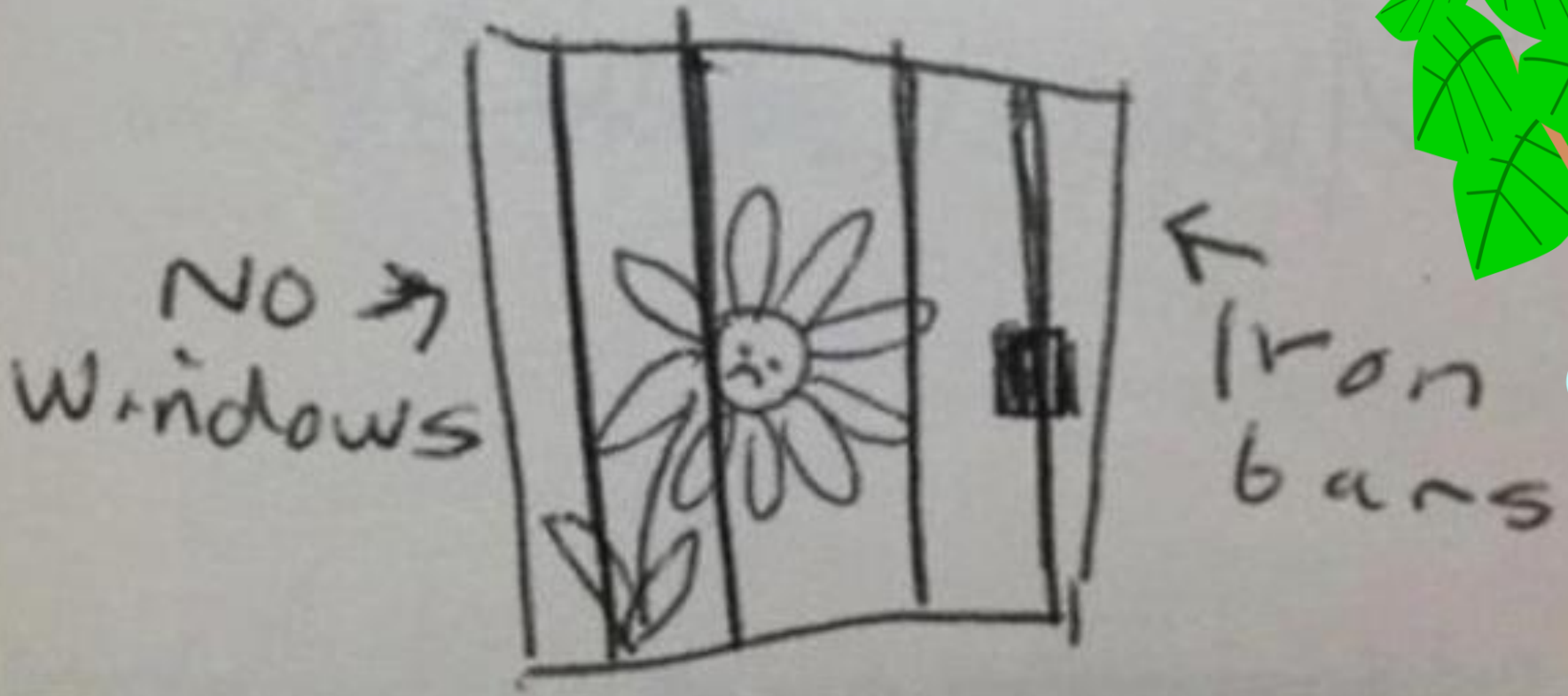

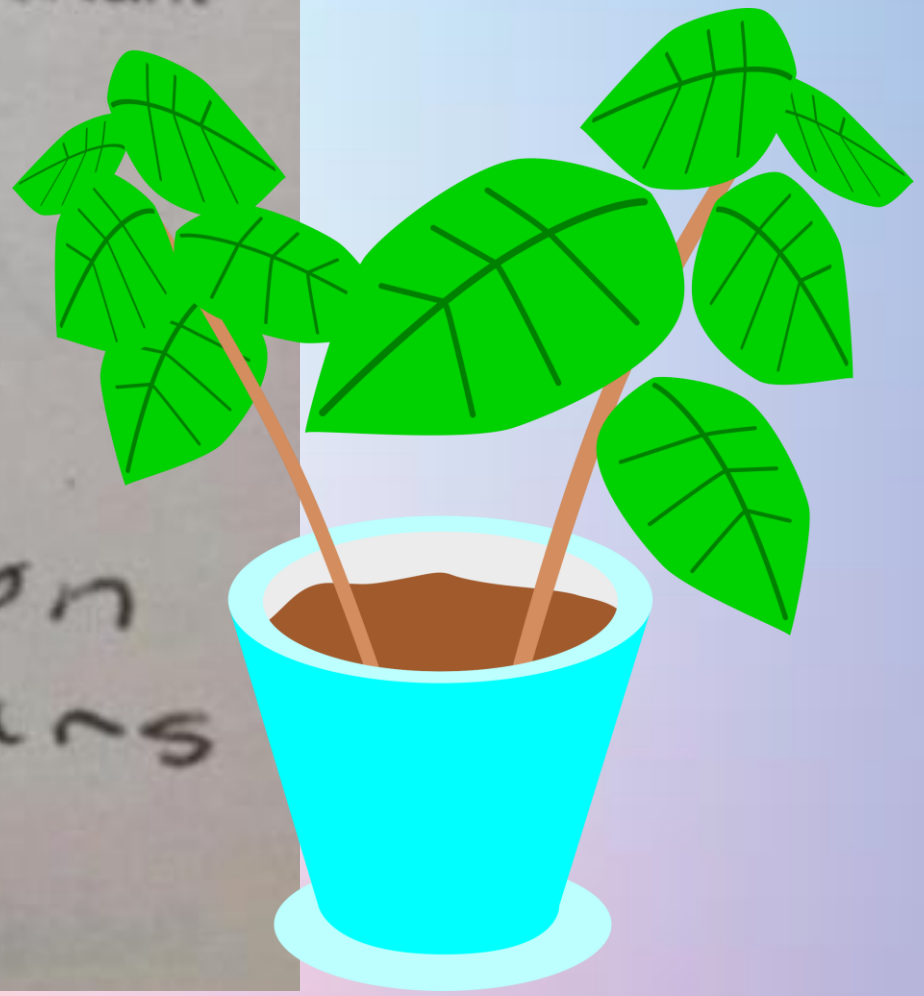

Draw a plant cell and identify its most important parts.

Q: Draw your favourite part of the mass.

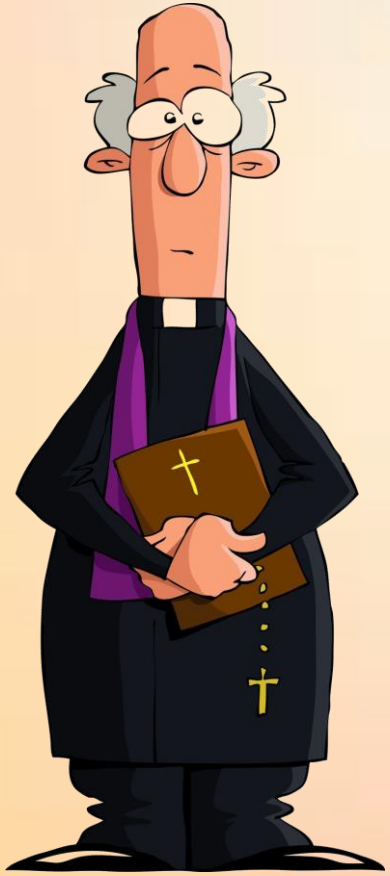

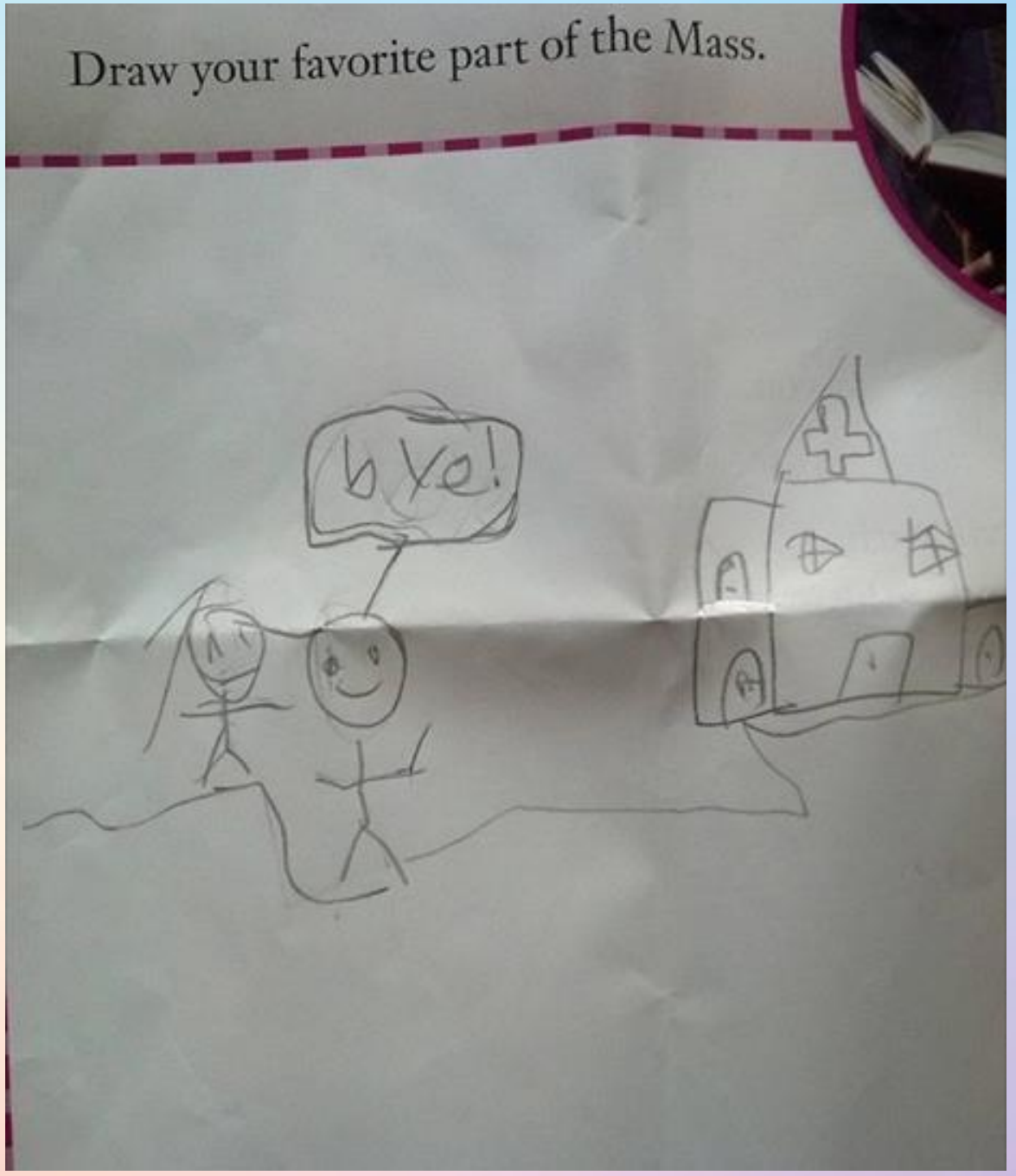

Answer:

Question and Answer

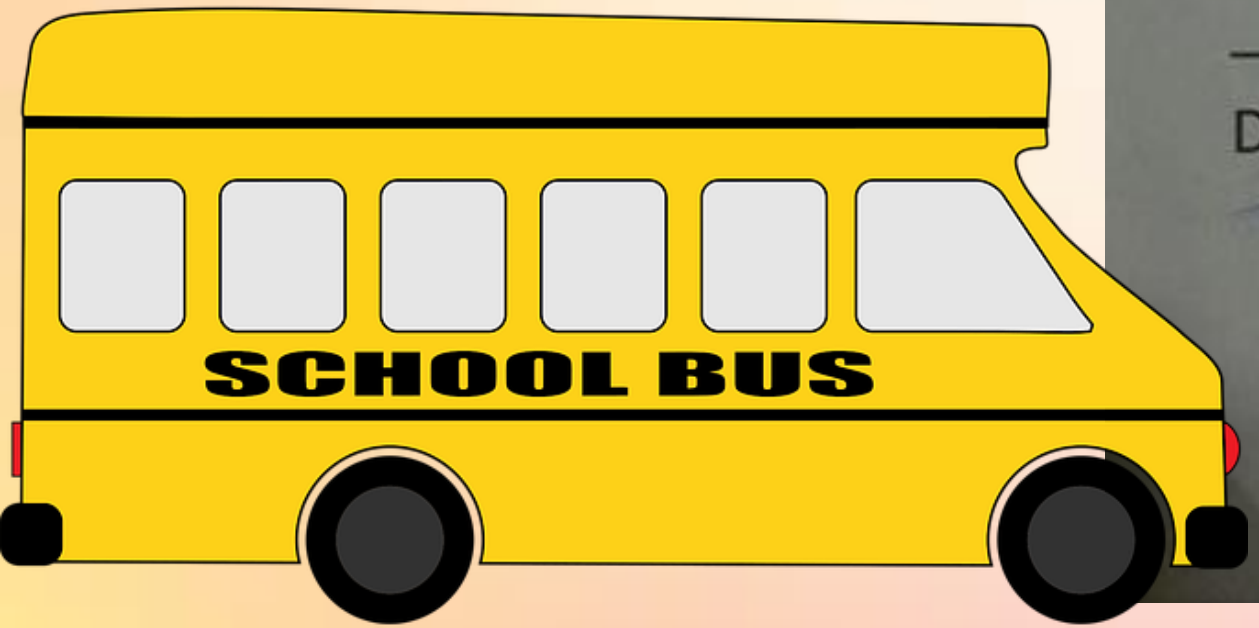

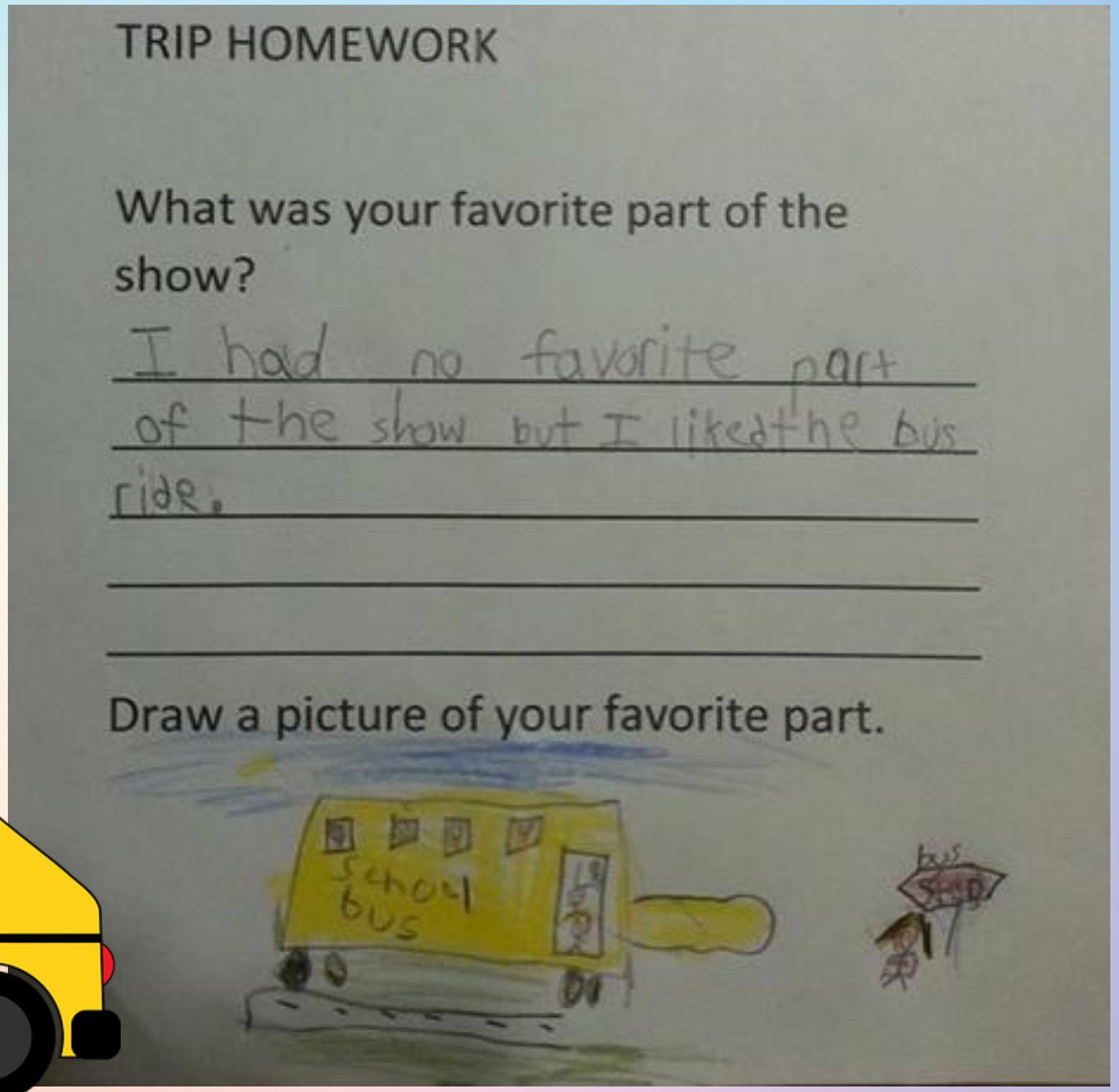

TRIP HOMEWORK

What was your favorite part of the show?

I had no favorite part of the show but I likeathe bus ride.

Draw a picture of your favorite part.

Question and Answer

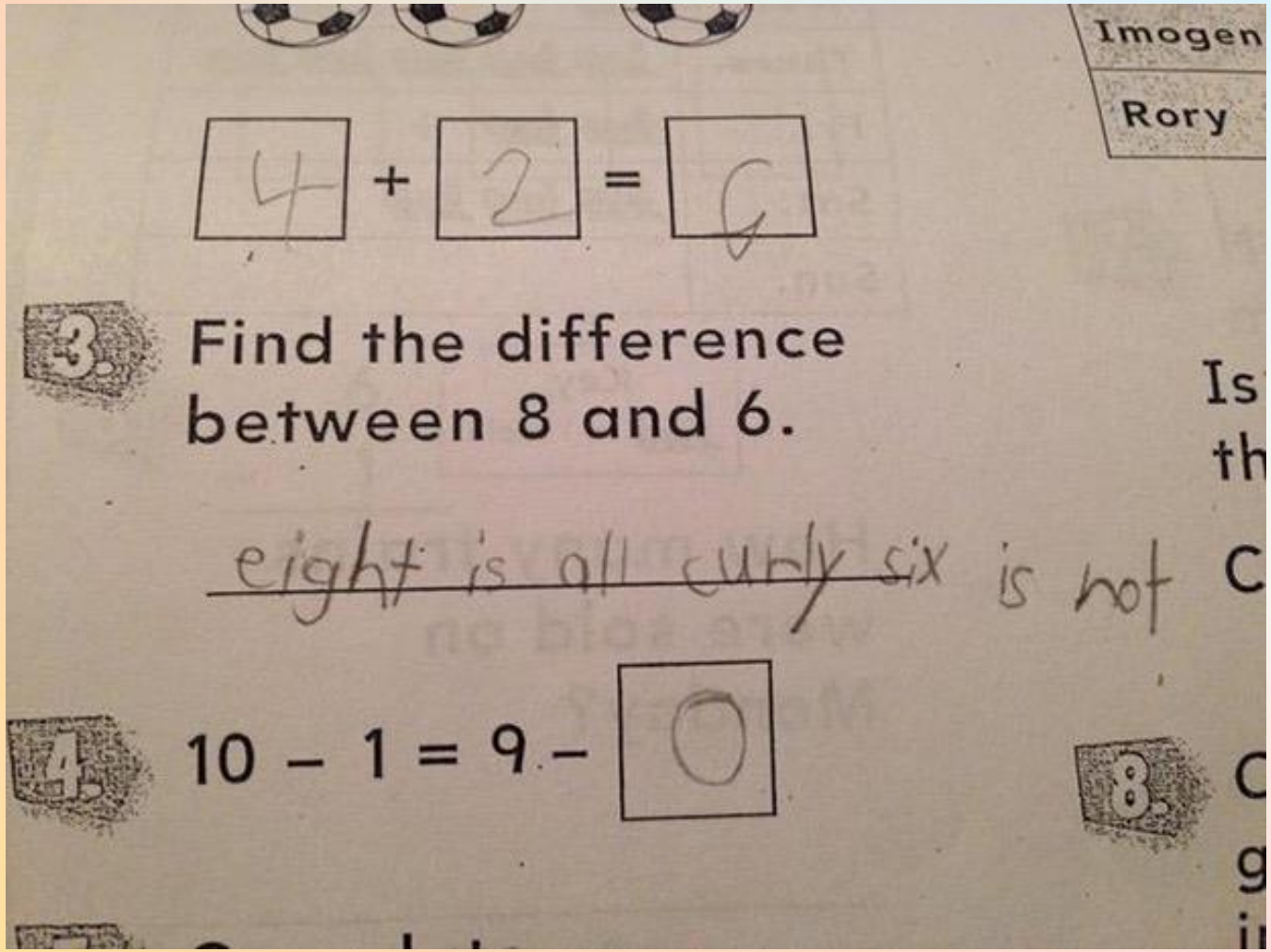

8

6

Question and Answer

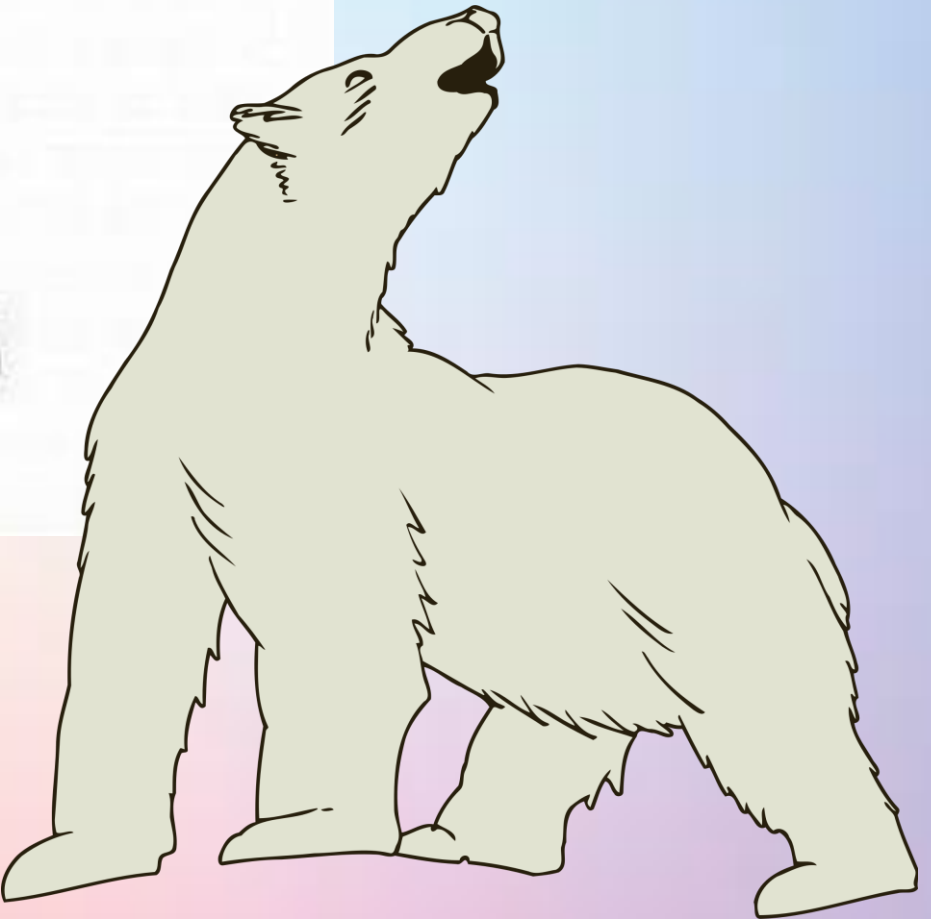

Name six animals which live specifically in the Arctic.

Two polar bears

~~Three~~ Four Seals

Question and Answer

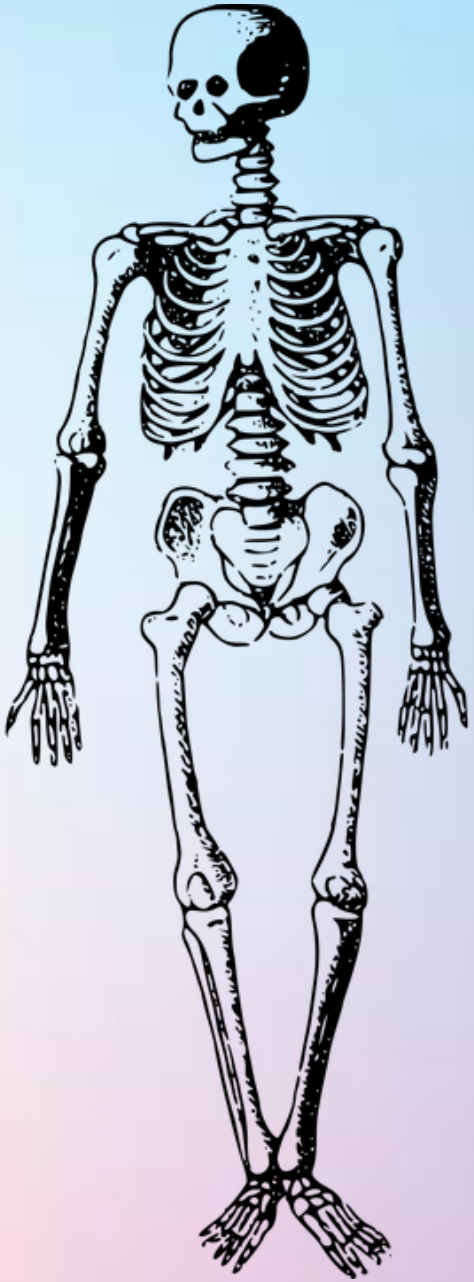

What is a fibula?

A little lie

Question and Answer

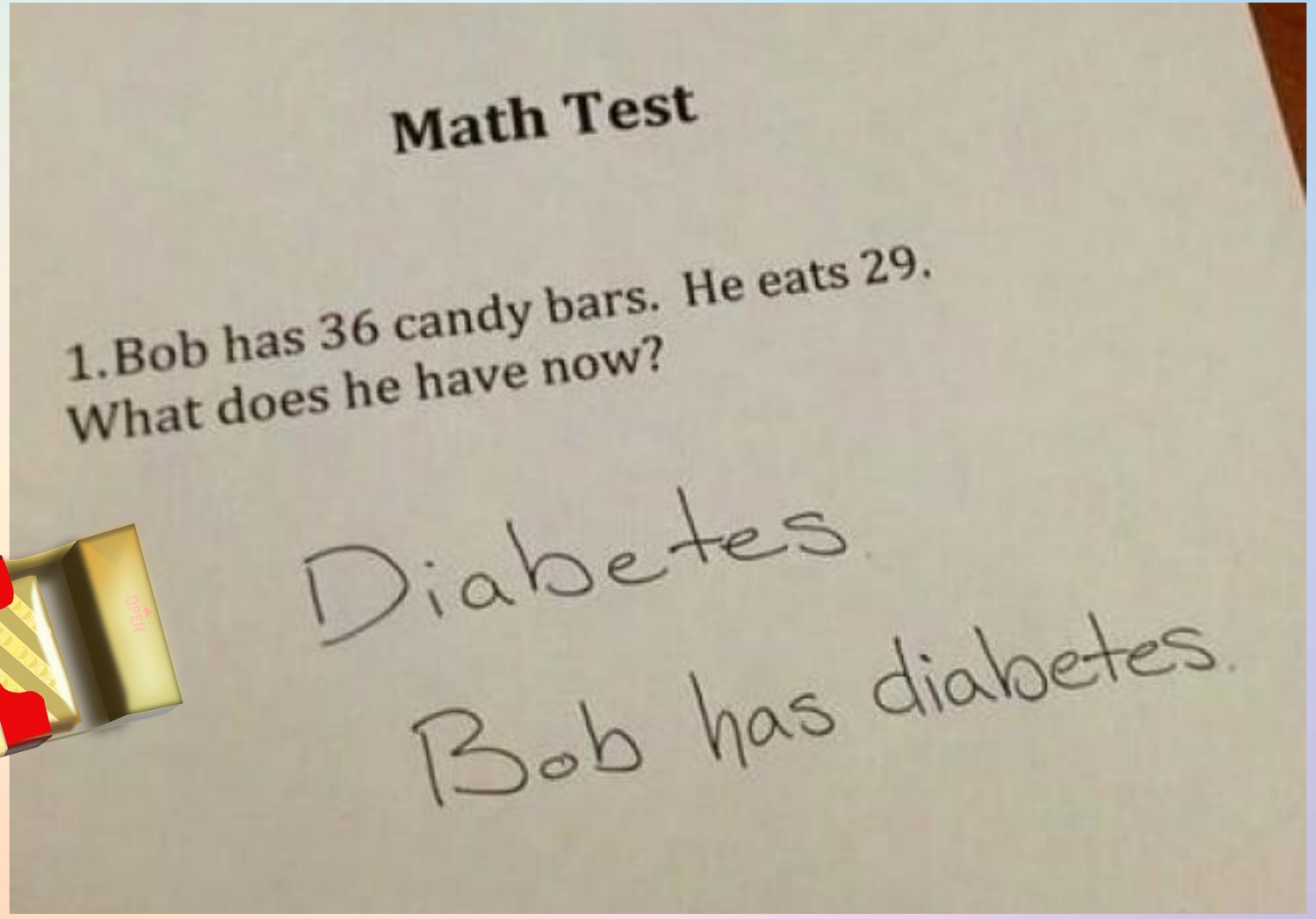

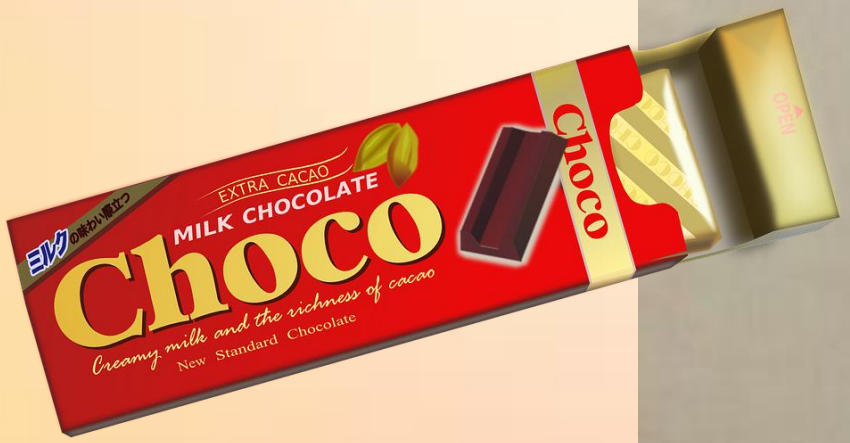

Q: What is a vacuum?

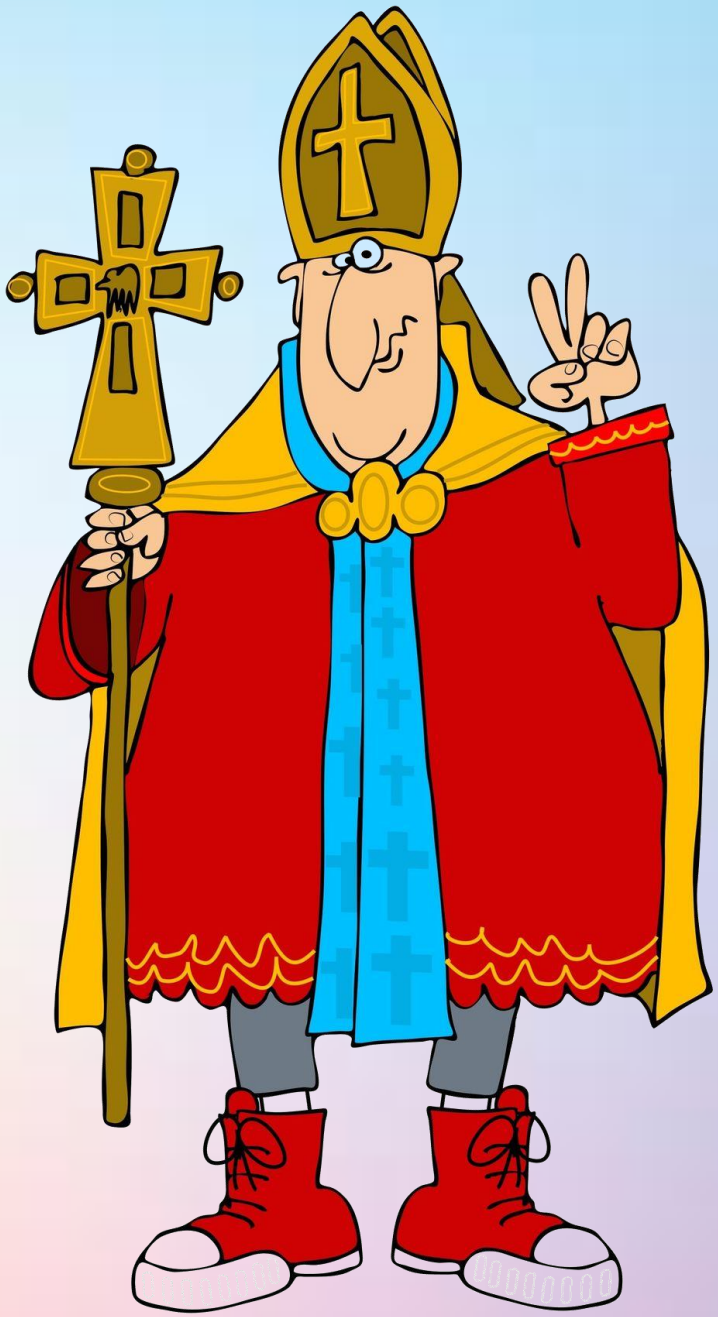

A: Vacuum: A large, empty space where the pope lives.

Q: Can you find it?

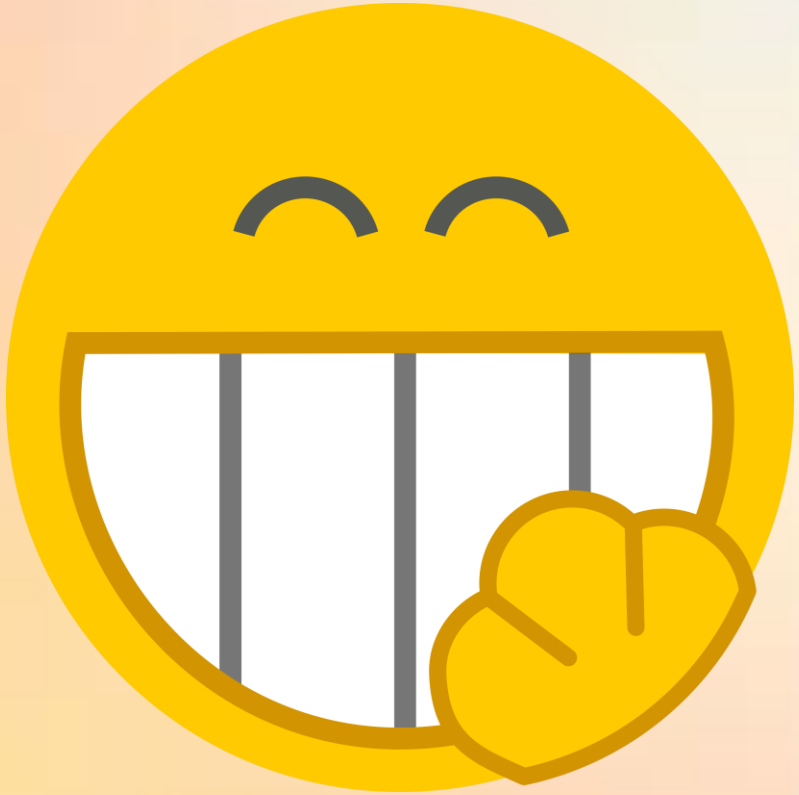

Answer:

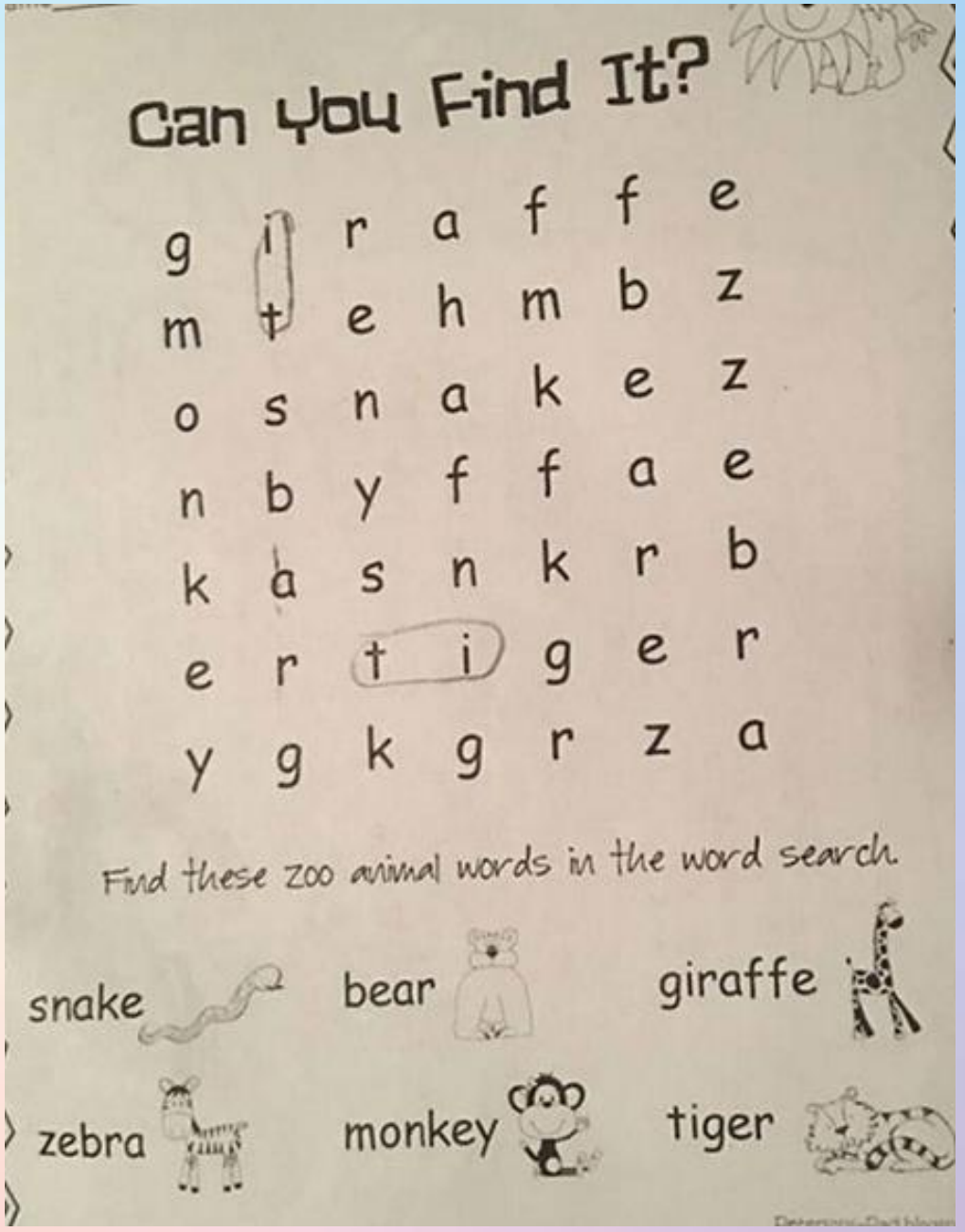

Question and Answer

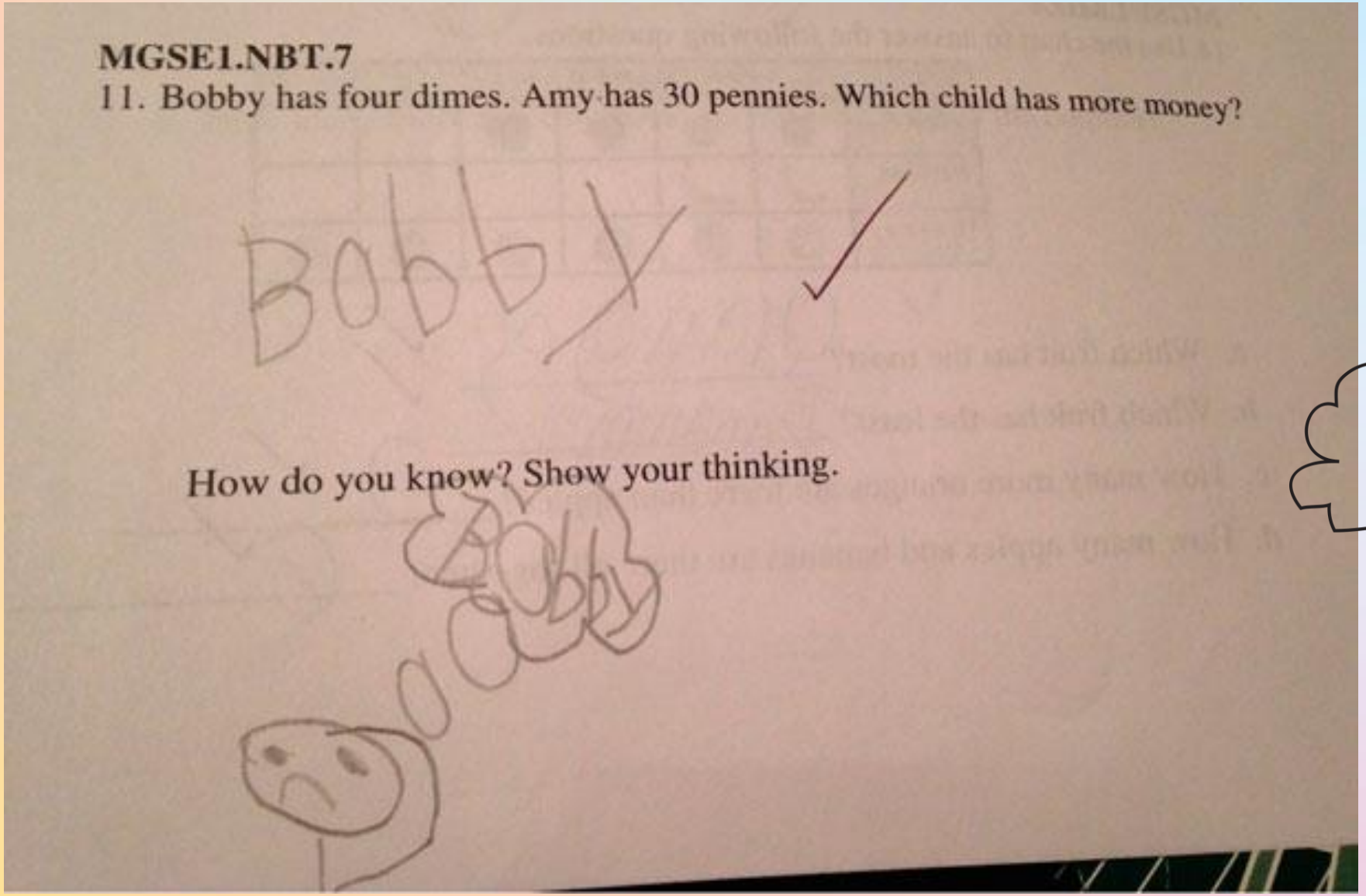

MGSE1.NBT.7

11.

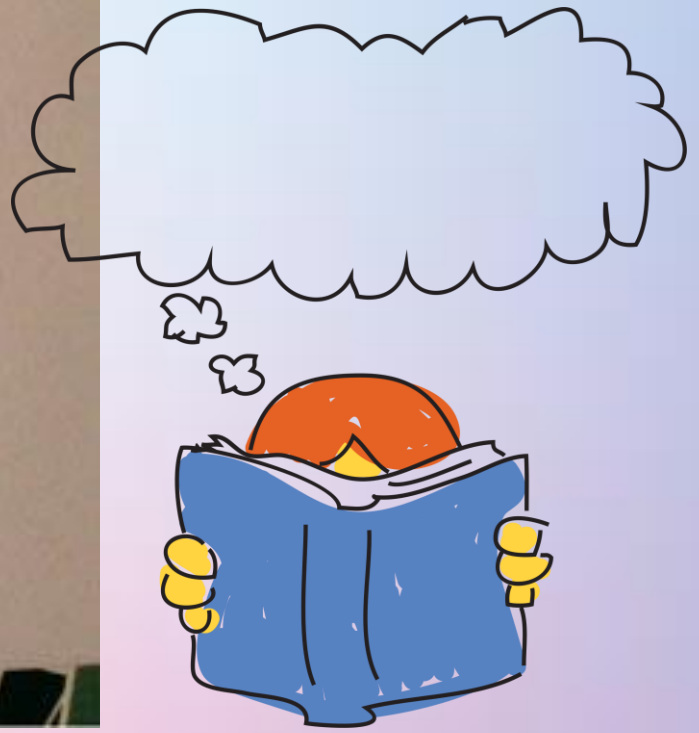

Bobby has four dimes. Amy has 30 pennies. Which child has more money?

Bobby

How do you know? Show your thinking.

Question and Answer

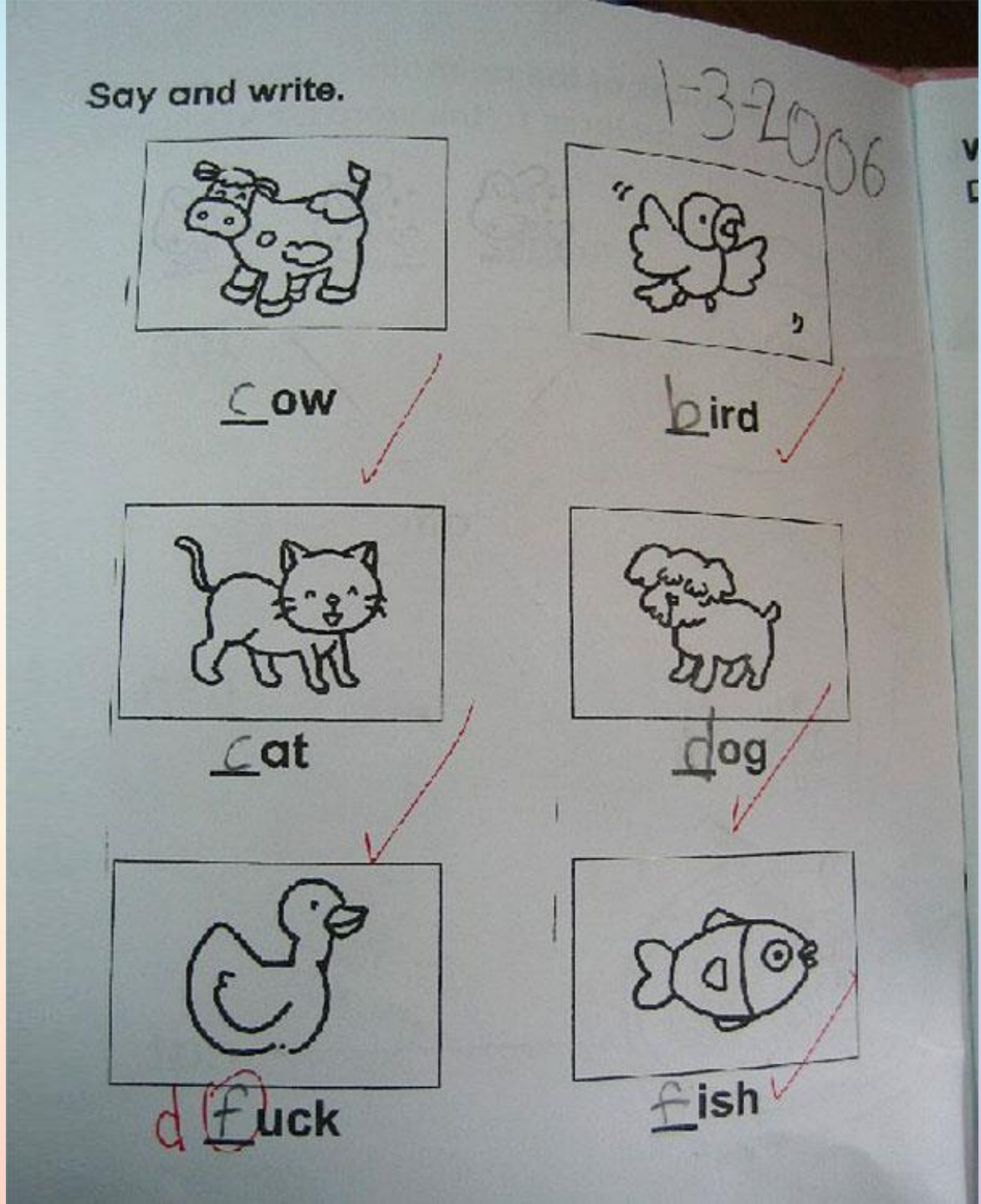

Q: Describe the function of the pistil.

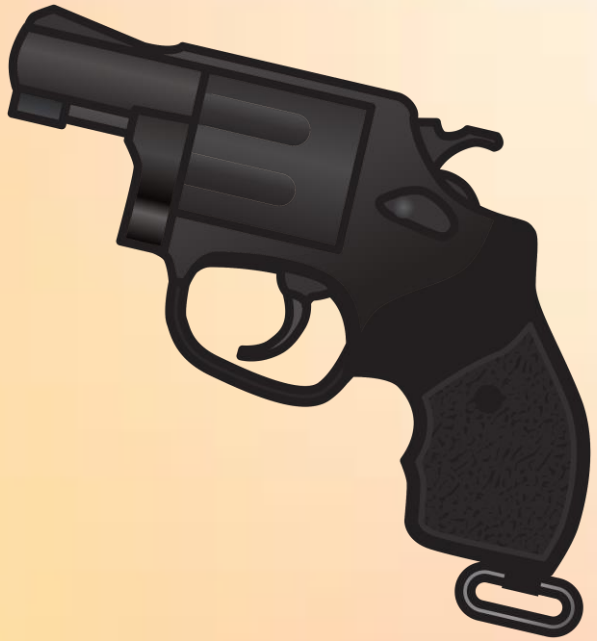

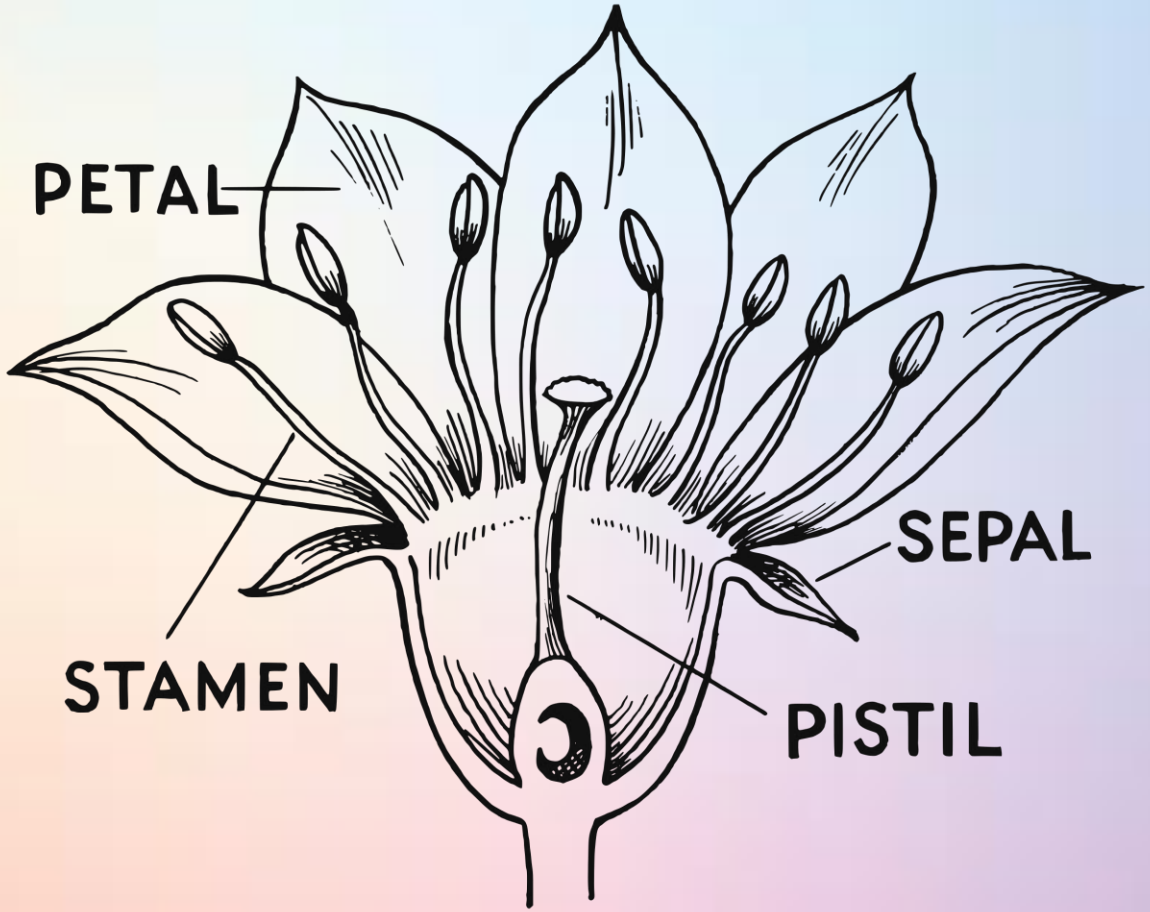

A: The pistol of a flower is its only protection against insects.

Q: What do you know about the Middle Ages?

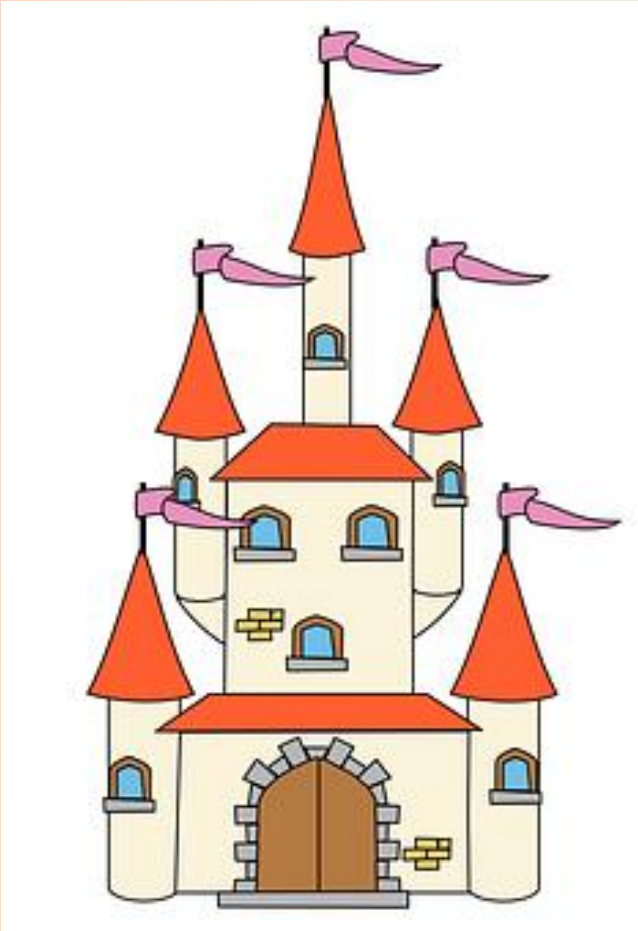

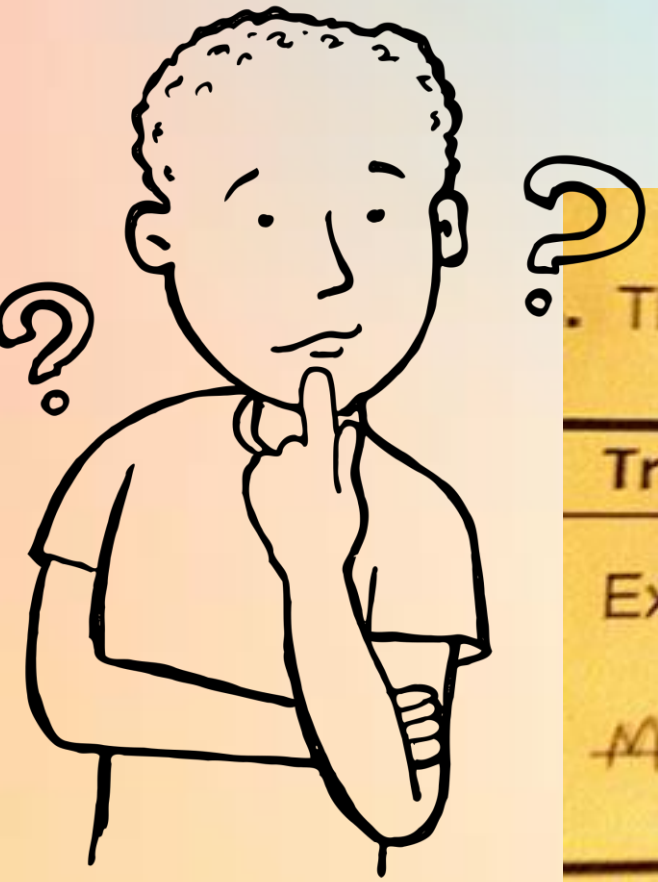

A: In midevil times most people were alliterate. The greatest writer of the futile ages was Chaucer, who wrote many poems and verses and also wrote literature.

Question and Answer

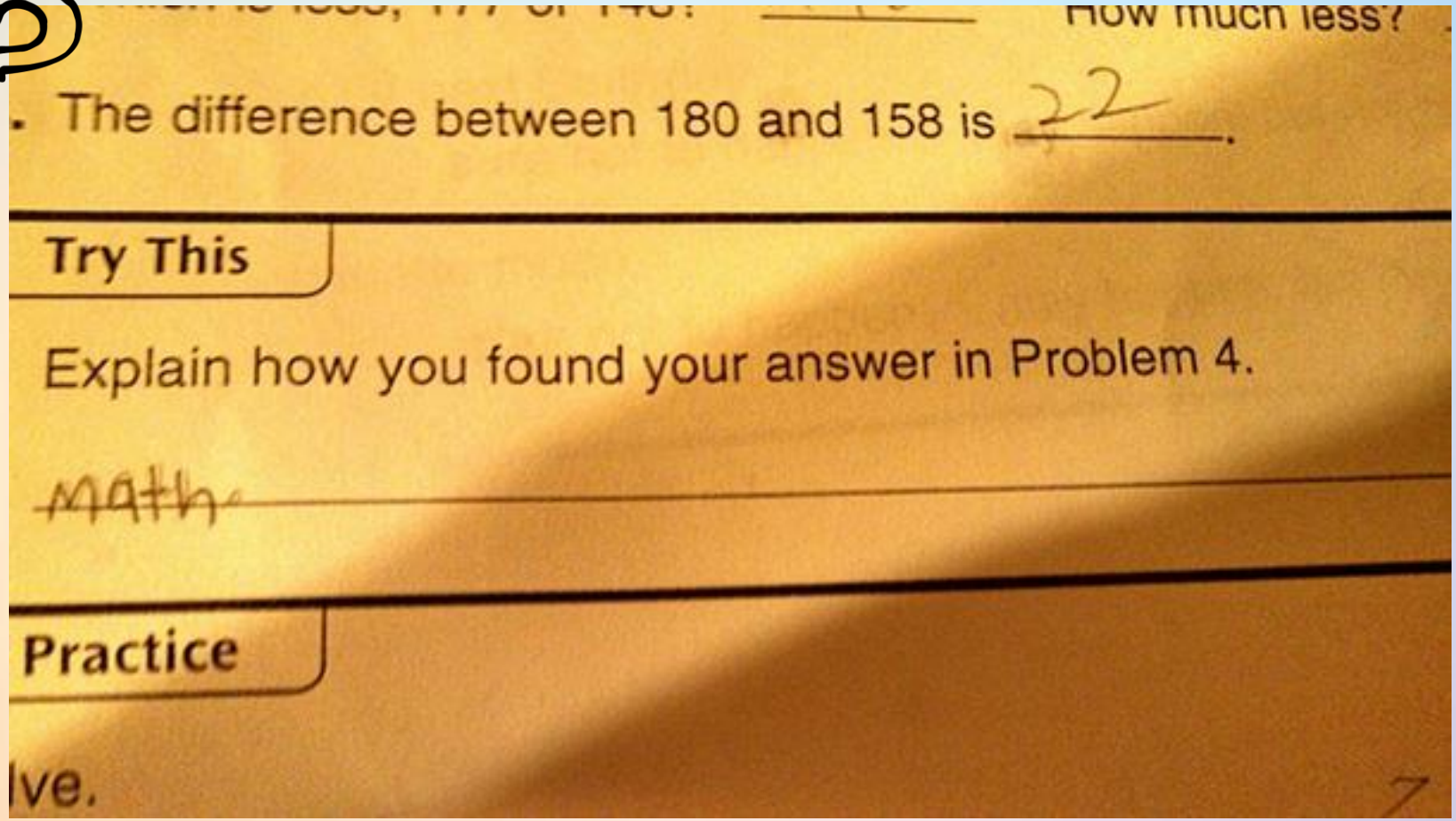

How much less?

. The difference between 180 and 158 is 22.

Try This

Explain how you found your answer in Problem 4.

math.

Practice

lve.

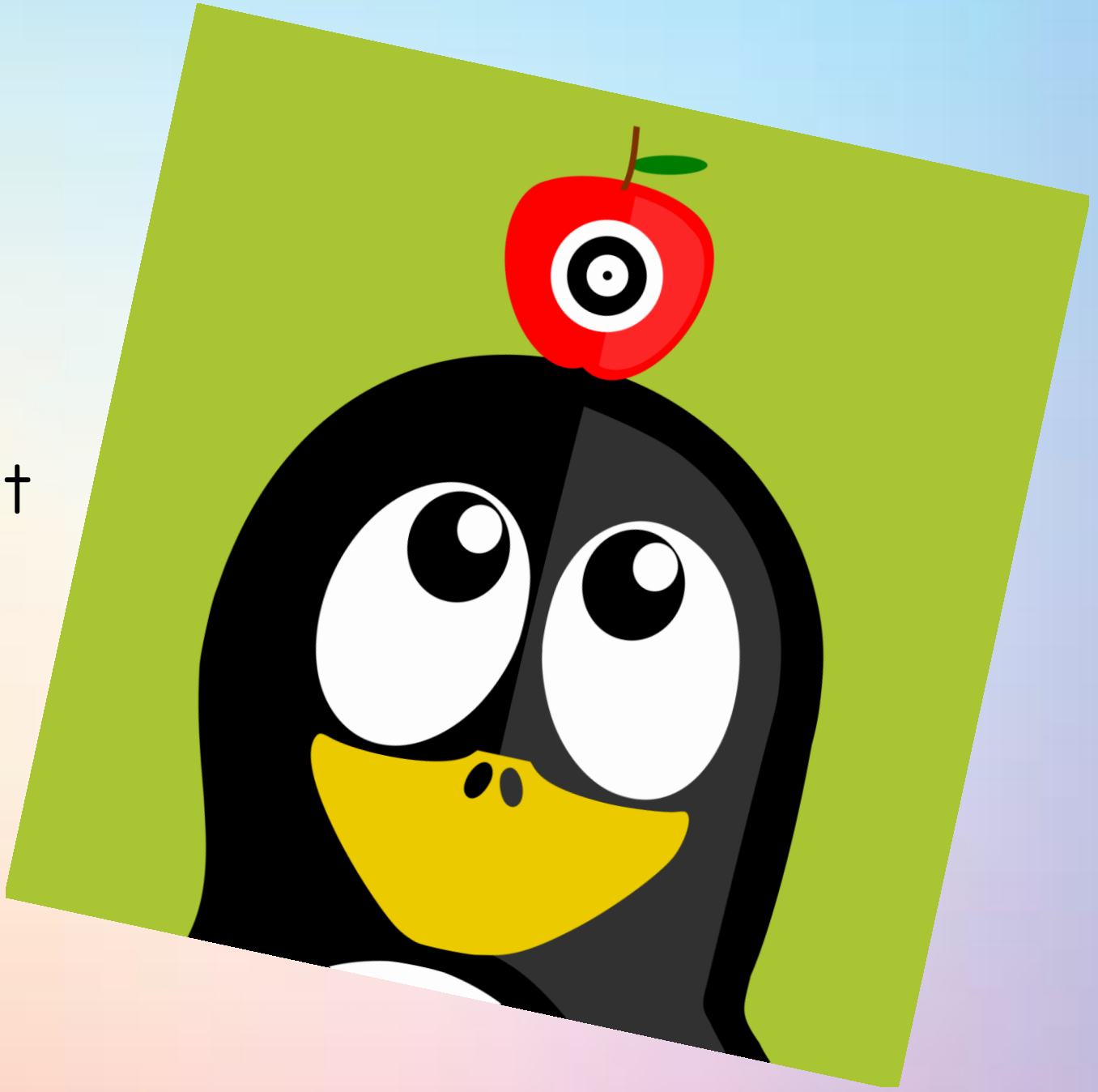

Q: Tell the story.

A: Another story was William Tell, who shot an arrow through an apple while standing on his son's head.

The End