Draw the Pointer

Name: _____ Class: _____

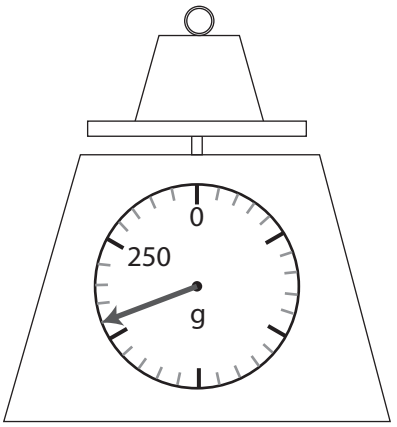

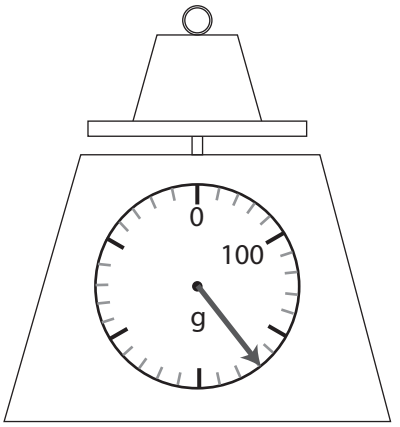

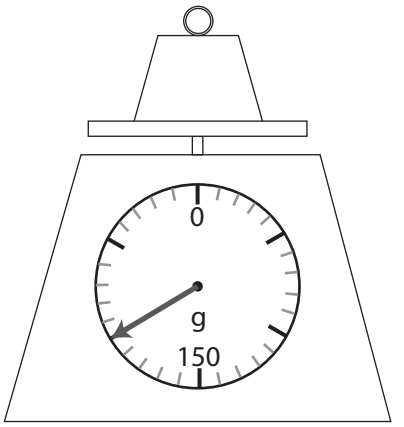

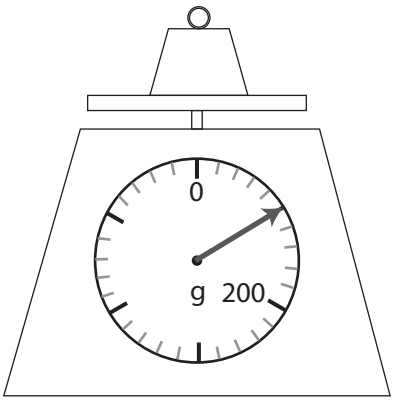

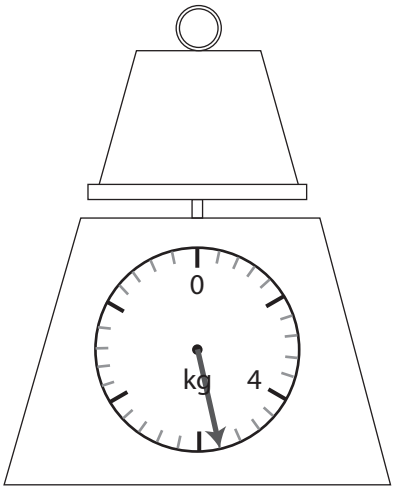

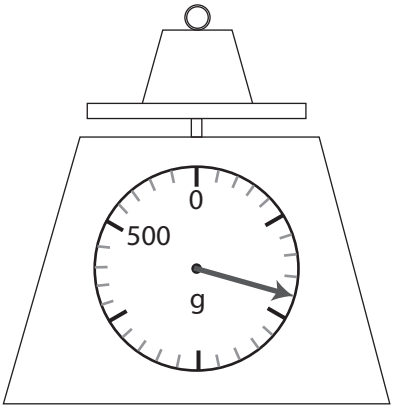

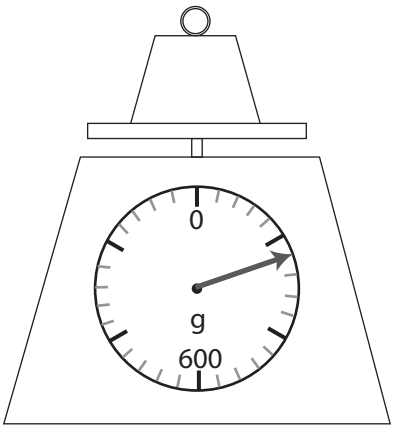

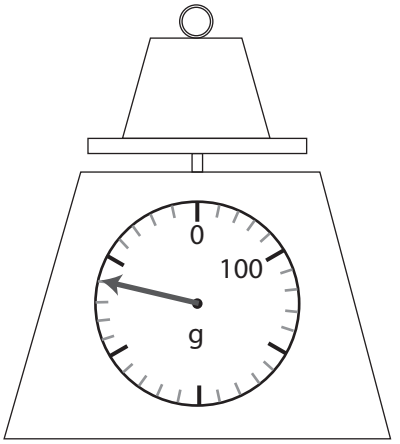

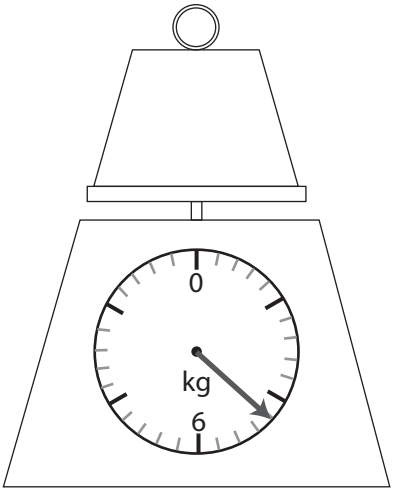

Read the following scales and fill in the masses. Answer in kilograms (kg) and grams (g).

copyright: www.mathinenglish.com

Answers

Read the following scales and fill in the masses. Answer in kilograms (kg) and grams (g).

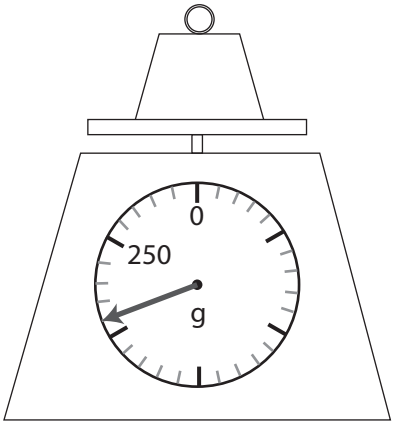

210 grams

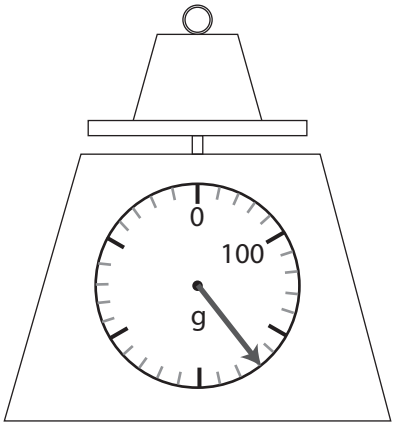

240 grams

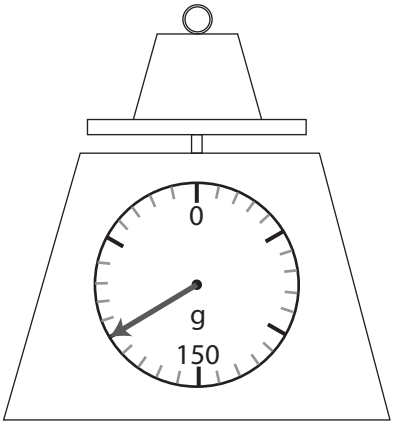

200 grams

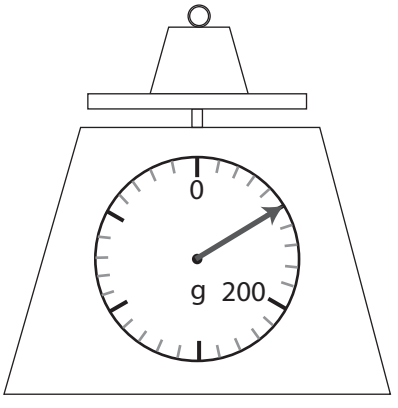

100 grams

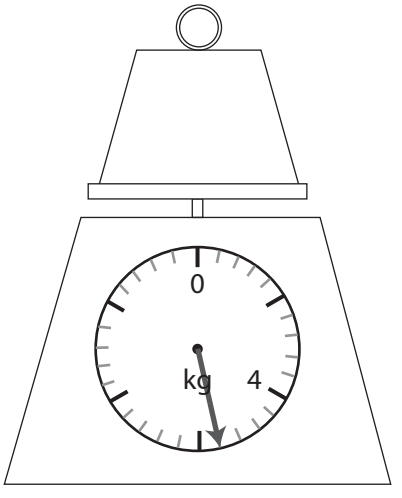

5 kg 600 grams

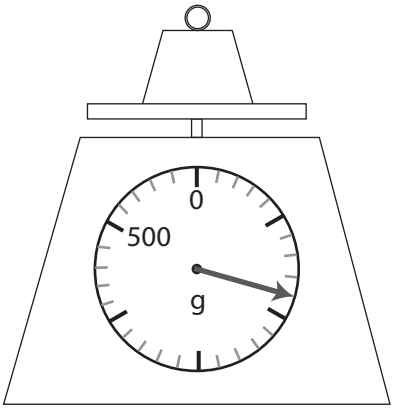

180 grams

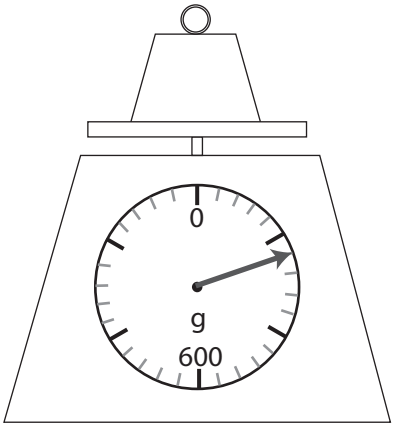

240 grams

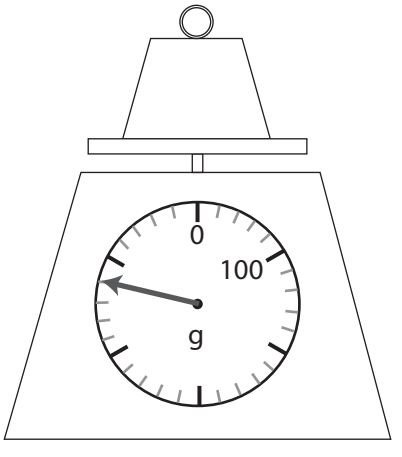

480 grams

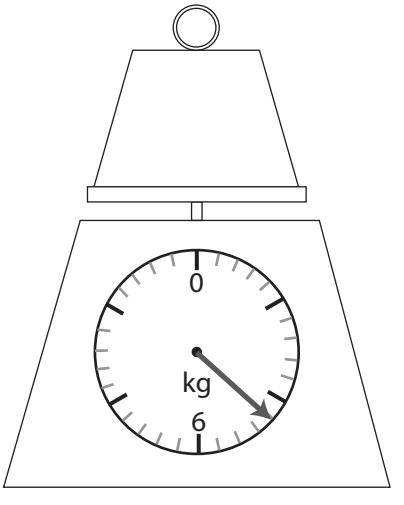

4 kg 400 grams

copyright: www.mathinenglish.com